U.S. Geography Unit

For Elementary and Middle School Students

Via Spaced Repetition

Study Aids to enhance the

General Knowledge of United States Political-State Borders,

Plus, US Major Rivers, Lakes, Mountain Ranges, and Points of Interest

(7 Continents and 5 Major Oceans included)

"I like geography. I like to know where places are."

– Tom Felton

"It is wonderful to be here in the great state of Chicago"

– Dan C. Quayle

"The study of geography is about more than just memorizing places on a map. It's about understanding the complexity of our world, appreciating the diversity of cultures that exists across continents. And, in the end, it's about using all that knowledge to help bridge divides and bring people together."

– Barrack Obama

I believe this unit is worthwhile and should be standard "walking around" general knowledge from students in their intermediate elementary years to adults that are 100 years old. A person should <u>not</u> need to search for this type of information on the internet. It should be known – committed to memory. It only takes a consistent, deliberate and intentional instructional effort to stress its importance to our students."

Blaine A. Helwig

December, 2017

The Importance and General Recommendations for Mastering Physical Geography

This physical geographic unit is designed to be implemented in pieces. For elementary students in the United States, learning and mastering the states and their capitols is usually a standard student expectation. Knowledge of geography assists students in other academic areas. It affords them a place to mentally cement a physical location to events that occur in their lives when learning basic US history or current events. It also allows them to make logical connections between historical and current events that occur between adjacent states or a geographical region. For example, when the infamous "Trail of Tears" is studied, students make connections of distances and specific States traversed westward towards the State of Oklahoma. In short, students gain familiarity in the country they reside. If they continue their studies to Canada – a major trading partner of the United States, Mexico and Central America – until all of North America is known, students' understanding and awareness of the world is heightened. The world is a large place, but as students master more and more areas, it shrinks – it becomes mentally manageable.

It is strongly recommended students start with the northeastern states and transition westward. This direction of study makes sense in terms of 'Manifest Destiny' and the general curricular implementation of United States history – from east to west. Additionally, many states in the northeast are smaller in area and more difficult for young students to learn that live outside that region. A common learning mistake that students make is when they skip around too much, and they do not repetitively and systematically memorize the states in a set pattern. This is one reason that many students struggle learning simple memorization tasks in school, too. For instance, this geography program is set-up and parsed in regions to assist students in focusing their study efforts. Students begin in the northeast and focus only on those states and capitols. But the teacher can use a spaced repetition (instructional) system (SRS) to significantly heighten their students' success in learning geography. If the **teacher prepares** their students **daily** – deliberately and systematically – **all** students master the content. Thus, if this material is taught in small chunks each day, students not only learn the information, but they retain it as well.

There is an introductory quiz in the first section. I recommend an initial assessment of students before beginning the geography unit. In my educational experience, the vast majority of students will not do very well regardless of socioeconomic status. Save the quizzes until the end of the unit, and then administer the same quiz to students. After that quiz is checked, hand out their initial quiz and students can compare their progress. Note: Currently, there are about 195 countries in the world.

Spaced Repetition Daily Practice – US Geography

On day 1, the teacher practices 'globally' with students – showing the northeastern states image on the document camera – and start the session **ONLY** with Maine, New Hampshire and Vermont and add in those states' capitols. Note: All the northeastern states and capitols must also be shown in print view of students – they need to know how each state and capitol is spelled by visual recognition – and not only by auditory review. This exercise is a quick – 3 to 5 minutes. Add the Atlantic Ocean into the practice session. Note: use a document camera or quick means to show these states. During my teaching days, I drew the geographic section on the white/black board – so the transition time was exceedingly fast to the daily SRS exercise. Make it fun as a daily learning task – challenge students – motivate your children to learn this type of information. It will assist the instruction in other areas of rapid memorization tasks – such as vocabulary acquisition, science processes or math fact operations in arithmetic.

On day 2, repeat the process: **Begin** with the same states – Maine, New Hampshire and Vermont and their capitols – the teacher points and students chorally repeat. After the students are successful on the first three states and their capitols, the teacher can add Massachusetts and its capitol, Boston. The students repeat this process until the first four states are memorized. The spaced repetition instructional process requires about 3 to 5 minutes.

On day 3, repeat the first three states in the same order as the day before (Note: We are not trying to fool the students with this systematic and repetitive process – please do not skip around), adding Rhode Island and Connecticut and their respective capitols. In only three days, the 'New England States' have been mastered. Continue the process on subsequent days until ALL the northeastern states and capitols are completed. Then, begin to skip around to 'test' students. *Note:* Refer to the group of 6 states as the 'New England States' and explain to students the reason those

Copyright 2017. Blaine A. Helwig. All Rights Reserved

states are called that descriptive phrase. Continue on subsequent days as you review. After a couple weeks, all students will know the geographic content – use (**laminated**) student practice resources with vis-à-vis (or fine point dry erase markers) to afford them individual practice in WRITING the correct location of the states, capitol or point of interest. Students can practice at home, as an early finisher activity to the daily core lesson or during 'free-time.'

This short SRS instructional process each day for only 5 to 10/12 minutes; however, the student outcomes are guaranteed with accountable learning for **ALL** students – encourage and praise their efforts. After all the states and capitols are learned through this spaced repetition system process, add important cities and physical geographical features during each section. For example, in the northeast, I would recommend including the following important cities: New York City, Philadelphia, Washington, D.C. (explain the meaning of D.C. – not residing in any specific state), and St. Lawrence River/Seaway. I also recommend taking the time to teach students the location of two of the Great Lakes in this region (Erie and Ontario), Chesapeake Bay, Niagara Falls, the six (6) New England States and the Appalachian Mountain Range. All of these states, capitols, important cities and physical features will surface as students study history and current events; however, they will *readily* know their relative and physical location to other important geographic areas and be better prepared to learn about the American historical experience. Note: The enclosed teacher and student study guides assist the teacher in the specificity of that geographical information.

A teacher can easily make student study guides for each geographical region – with the answer key on the backside by coping and laminating the student independent resource on 60 to 65 bond weight paper so students can use these aids with vis-à-vis/dry erase markers. Again, the students can practice on their own during independent learning or when finishing an assignment early. Additionally, the teacher can collect the laminated study aids (different colors for each geographical region) and use the resource for several school years to save on paper.

This unit allows the teacher to efficiently and effectively use the unit with limited preparation time – except for copying the resources and explaining their appropriate use by students. Students will do well, extremely well, if the teacher prepares them for success for the assessment. It is also recommended on the intermediate geography sections (i.e., NE, Southern, Great Plains, SW and Mountain/Pacific) that the teacher give a formative test two or three days prior to the officially scheduled one. In doing so, the teacher (and the students) can verify that they have mastered the material. It also diagnostically indicates to the teacher (and student) what capitols and states they have yet to master. Then, the teacher can focus on those specific states. In doing so, the mass of students score perfect papers on the summative assessment demonstrating mastery of the geographic content. Remember, students are between 9 to 14 years old; thus, guide them to academic success!

At the end of the United States physical geography unit, as a teacher, I required each 5th grade student to select a state to research and write a report – with poster board – and present to their classmates. I strongly recommend being very specific on expectations, inclusions, neatness and quality work. Students should also practice their presentations prior to their scheduled class time. Some students wrote and presented using a PowerPoint or a similar digital format. However, each teacher understands the demands and dynamics of their classroom; hence, these curricular decisions and any curricular extensions must always remain with each classroom teacher.

I believe acquiring geographical knowledge – the United States and other country's physical locations is a worthwhile and pragmatic objective for 4th and 5th grade elementary students as well as middle school students. I feel I was fortunate to learn United States geography in my elementary school when I was a fifth-grade student over five decades ago in addition to mastering world geography when I was in high school and university. This knowledge has proved invaluable throughout my reading, travels, academic study and my professional careers. It has always provided me the ability to 'ground information' to a fixed point on the globe affording me the ability to retain that knowledge long-term. As Francis Bacon, the philosopher and statesman, stated approximately 500 years ago, "Knowledge is Power." Geographical knowledge is critical to sufficiently understanding one's world at the appropriate age. I hope this unit guides, motivates and teaches students to successfully understand and mentally navigate the physical world that surrounds them.

Blaine C. Helwig

Copyright 2017. Blaine A. Helwig. All Rights Reserved

UNITED STATES GEOGRAPHY UNIT

– Table of Contents –

Geographical Topic		Page
Importance and General Recommendations - Mastering Physical Geography		***i & ii***
Part 1: World Geography Maps Content:		**1**
Initial Geography Quiz, World Globe, World Map – Continents & Oceans		**2 - 7**
Part 2: United States Geography Contents:		**8**
Northeastern States	Teacher – Whole Class Spaced Rep. Resource	**9 & 10**
	Independent Practice – Student Resource	**11 & 12**
	Northeastern Section Assessment with Key	**13 - 16**
Southern States	Teacher – Whole Class Spaced Rep. Resource	**17 & 18**
	Independent Practice – Student Resource	**19 & 20**
	Southern Section Assessment with Key	**21 - 24**
Great Plains States	Teacher – Whole Class Spaced Rep. Resource	**25 & 26**
	Independent Practice – Student Resource	**27 & 28**
	Great Plains Section Assessment with Key	**29 - 32**
Southwestern States	Teacher – Whole Class Spaced Rep. Resource	**33 & 34**
	Independent Practice – Student Resource	**35 & 36**
	Southwestern Section Assessment with Key	**37 & 38**
Pacific and Mountain States	Teacher – Whole Class Spaced Rep. Resource	**39 & 40**
	Independent Practice – Student Resource	**41 & 42**
	Pacific/Mountain Section Assessment with Key	**43 - 46**
Cumulative Assessment: All 50 States	Student Assessment	**47 - 51**
	Solution Key for Student Assessment	**52 - 54**
	Blank United States Map – All 50 States	**55**

Copyright 2017. Blaine A. Helwig. All Rights Reserved

Part 1

World Geography

This Section Contains:

1.) Initial Geography Quiz
2.) Globe Map with Important Features
3.) Globe Map with Important Features - Solutions
4.) World Map: Learning the Continents and Oceans
5.) World Map: Learning the Continents and Oceans – Solutions
6.) Blank World Map Template

"I am a citizen of the world" – **Diogenes, circa 412 BC**

Copyright 2017. Blaine A. Helwig. All Rights Reserved

INITIAL GEOGRAPHY KNOWLEDGE SURVEY

Name: _____ Grade: _____ Teacher: _____ Date: _____

Directions: Answer the following questions. There is no grade. Pretest: *"What do you already know?"*

How many <u>continents</u> can you name?
1._____
2._____
3._____
4._____
5._____
6._____
7._____
How many <u>oceans</u> can you name?
1._____
2._____
3._____
4._____
5._____
How many <u>Great Lakes</u> can you name?
1._____
2._____
3._____
4._____
5._____
How many <u>countries</u> do think there are in the world?
1._____
How many <u>MAJOR Rivers</u> can you name in North America?
1._____
2._____

3._____
4._____
5._____
6._____
7._____
How many <u>MAJOR Rivers</u> can you name in other countries?
1._____
2._____
3._____
4._____
5._____
6._____
7._____
Name 2 <u>major MOUNTAIN</u> ranges in North America.
1._____
2._____
Name 3 <u>major MOUNTAIN</u> ranges in other continents.
1._____
2._____
3._____
Name 4 major US cities that are NOT state capitols?
1._____
2._____
3._____
4._____

What is the horizontal imaginary line circling the globe called?
1._____
Name as many <u>countries</u> as you can.
1._____
2._____
3._____
4._____
5._____
6._____
7._____
8._____
9._____
10._____
11._____
12._____
13._____
14._____
15._____
16._____
17._____
18._____
19._____
20._____
21._____
22._____

Copyright 2017. Blaine A. Helwig. All Rights Reserved

WORLD GLOBE

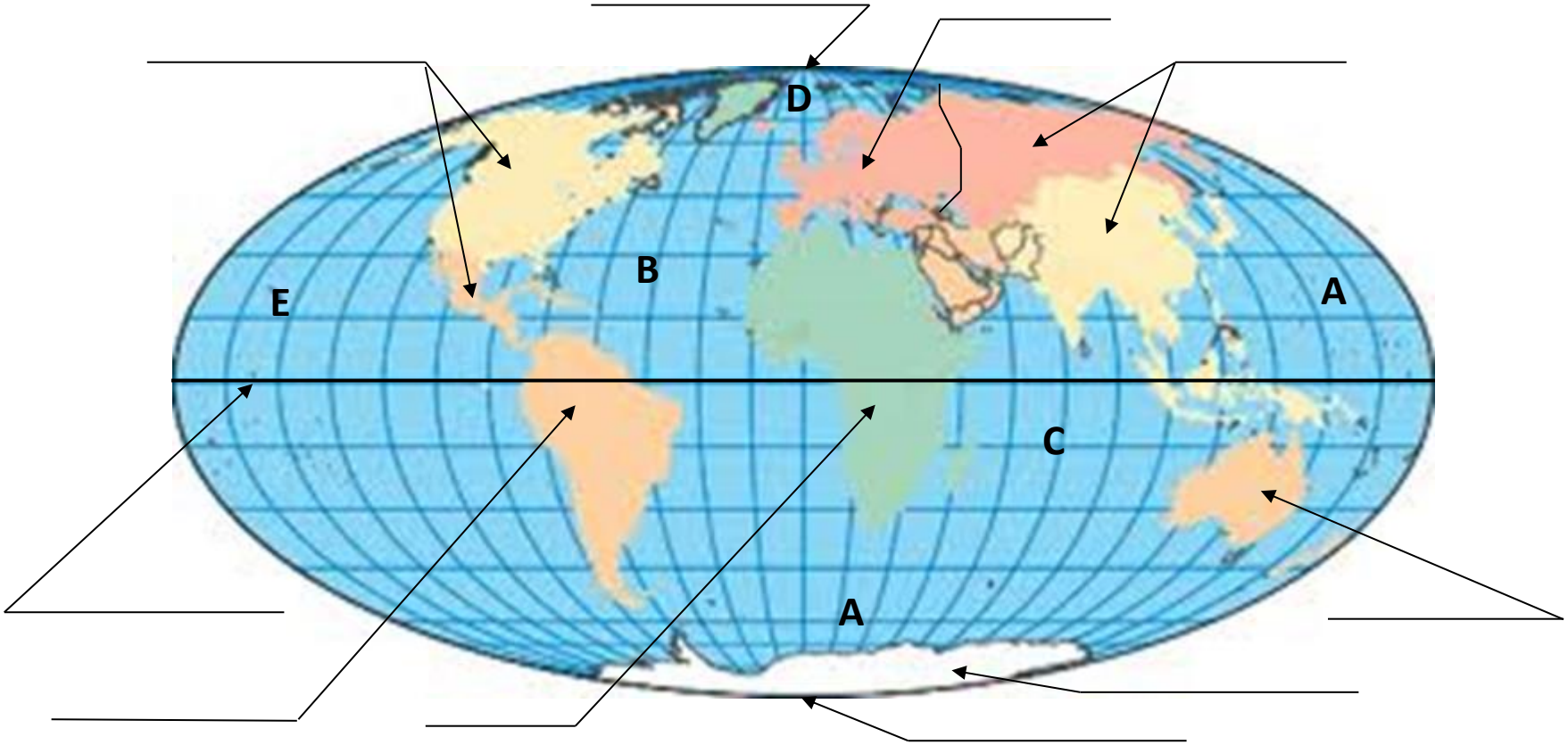

Directions: Use the word bank to write the correct location of each correct geographical locatoin on the lines provided.

WORD BANK					
	North America	Africa	Equator	Antarctica	Europe
	South America	Pacific Ocean	Australia	Indian Ocean	Arctic Ocean
	Asia	Antarctic/Southern Ocean	South Pole	North Pole	Atlantic Ocean

OCEANS: A.) _____ **B.)** _____ **C.)** _____ **D.)** _____ **E.)** _____

Copyright 2017. Blaine A. Helwig. All Rights Reserved

SOLUTION

WORLD GLOBE

SOLUTION

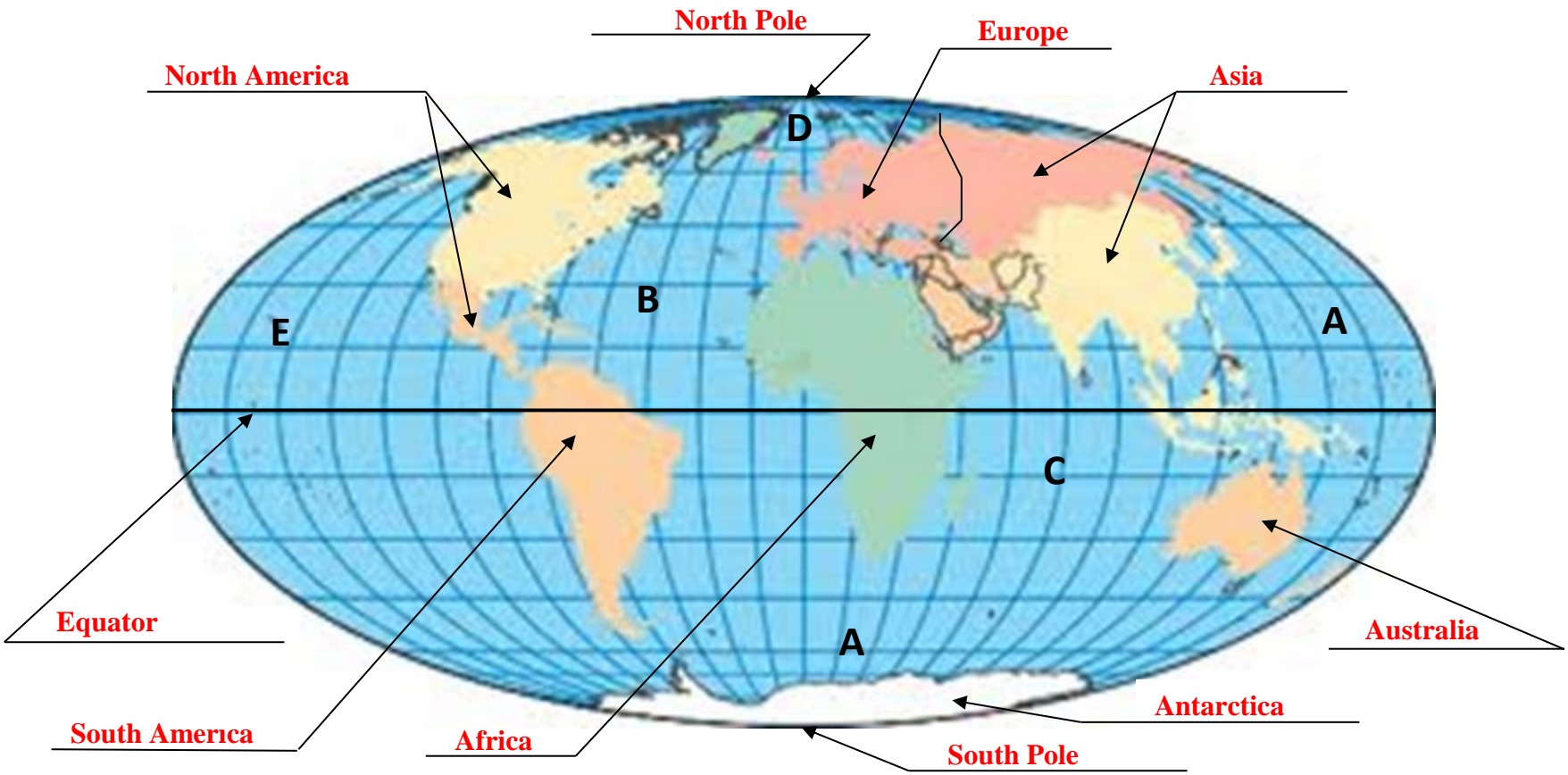

Directions: Use the word bank to write the correct location of each geographical word on the lines provided.

WORD BANK					
	North America	Africa	Equator	Antarctica	Europe
	South America	Pacific Ocean	Australia	Indian Ocean	Arctic Ocean
	Asia	Antarctic/Southern Ocean	South Pole	North Pole	Atlantic Ocean

OCEANS: A.) Antarctica B.) Atlantic C.) Indian D.) Arctic E.) Pacific

Copyright 2017. Blaine A. Helwig. All Rights Reserved

WORLD – Continents and Oceans

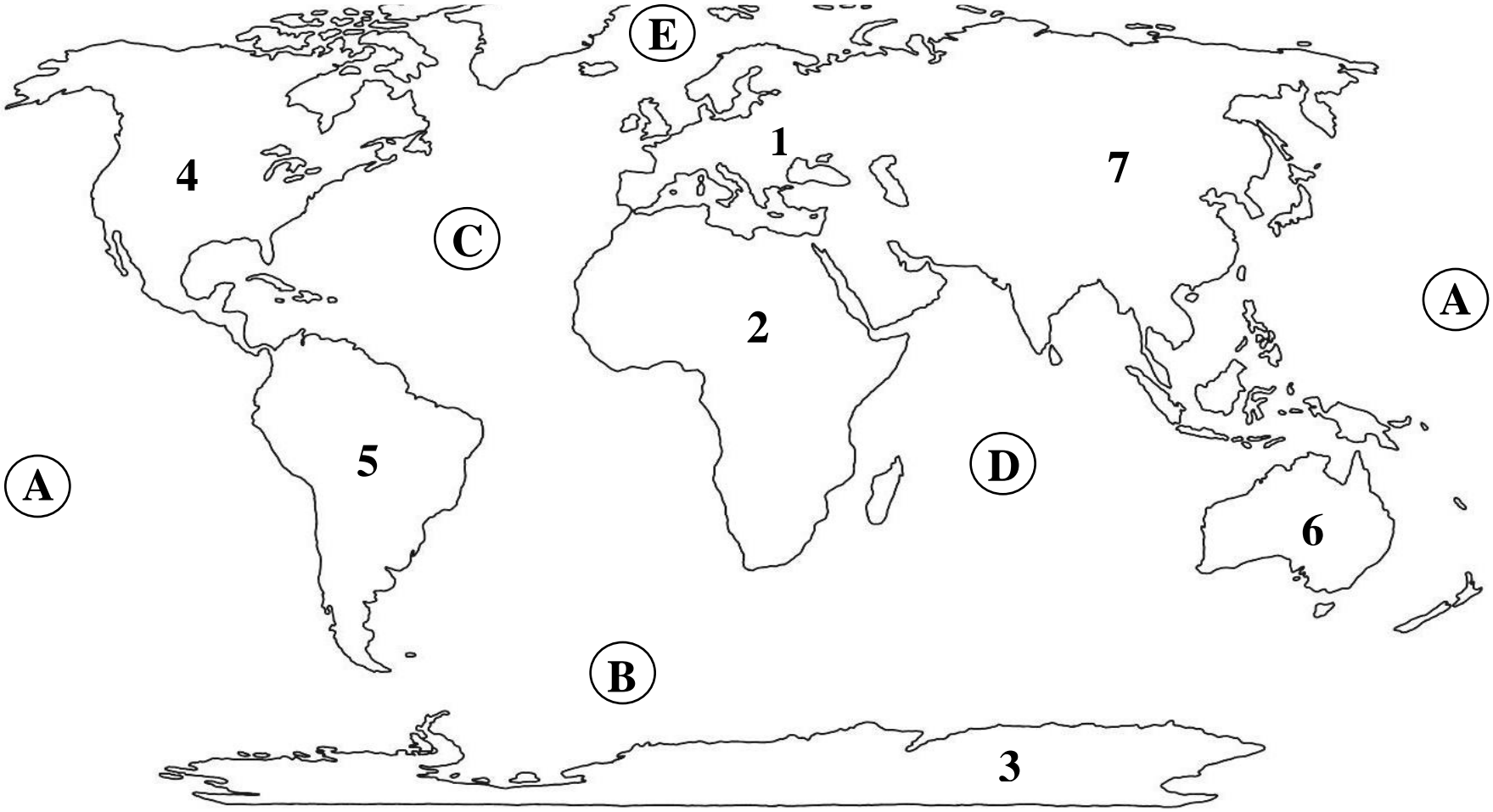

Directions: Label the Seven (7) Continents and Five (5) Oceans next to the letter or number on the space provided. Use the Word Bank to assist with the correct spellings.

WORD BANK	
	CONTINENTS: Africa, Antarctica, Asia, Australia, Europe, North America, South America.
	OCEANS: Antarctica (Southern), Arctic, Atlantic, Indian, Pacific

ANSWERS	
	CONTINENTS: 1.) _____ 2.) _____ 3.) _____
	4.) _____ 5.) _____ 6.) _____
	7.) _____ **OCEANS:** A.) _____
	B.) _____ C.) _____ D.) _____ E.) _____

Copyright 2017. Blaine A. Helwig. All Rights Reserved

SOLUTION WORLD – Continents and Oceans SOLUTION

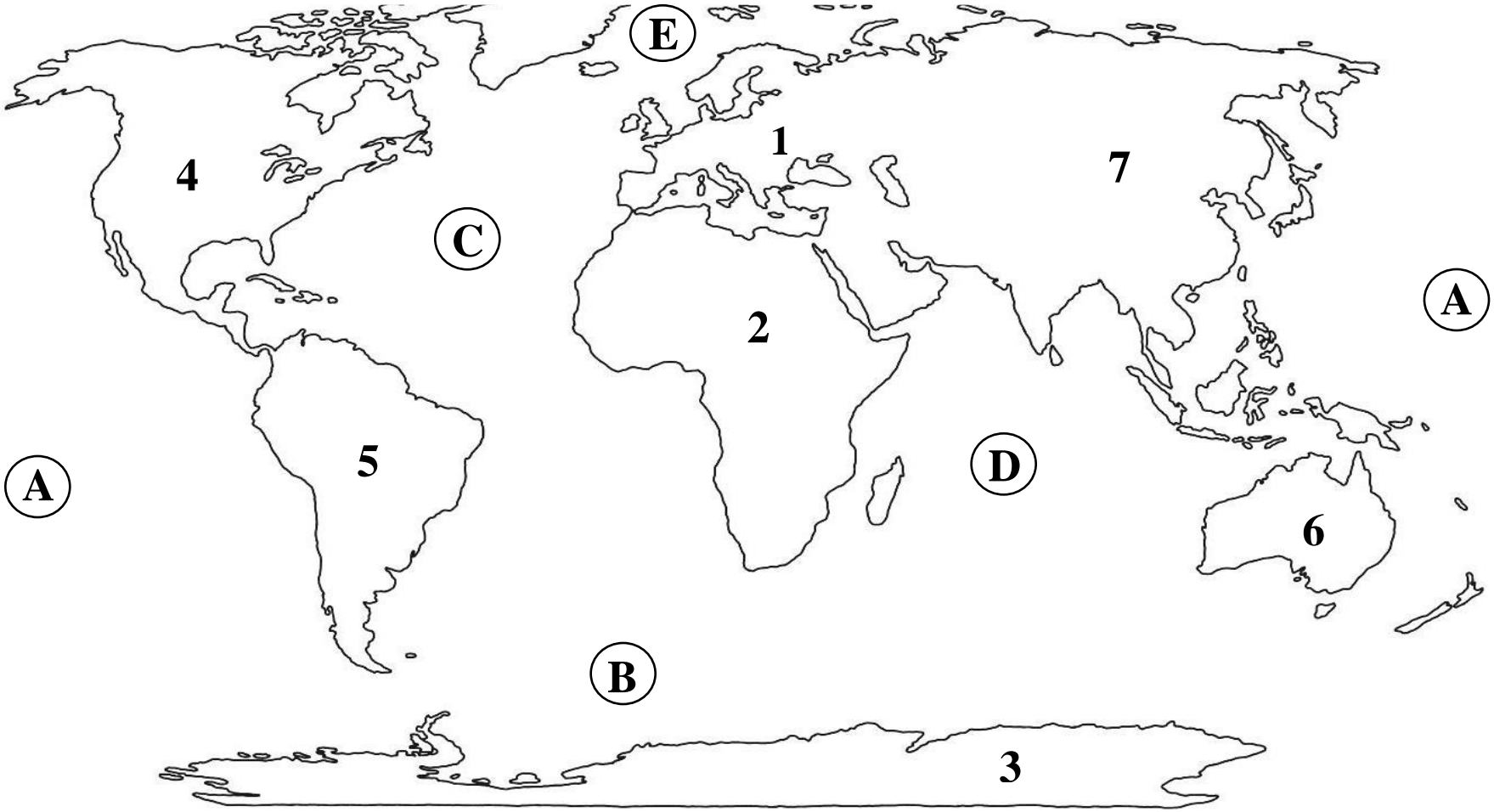

Directions: Label the Seven (7) Continents and Five (5) Oceans next to the letter or number on the space provided. Use the Word Bank to assist with the correct spellings.

WORD BANK	
	CONTINENTS: Africa, Antarctica, Asia, Australia, Europe, North America, South America.
	OCEANS: Antarctica (Southern), Arctic, Atlantic, Indian, Pacific

ANSWERS	
	CONTINENTS: 1.) Europe 2.) Africa 3.) Antartica
	4.) North America 5.) South America 6.) Australia
	7.) Asia **OCEANS:** A.) Pacific
	B.) Antarctic/Southern C.) Atlantic D.) Indian E.) Arctic

Copyright 2017. Blaine A. Helwig. All Rights Reserved

WORLD MAP

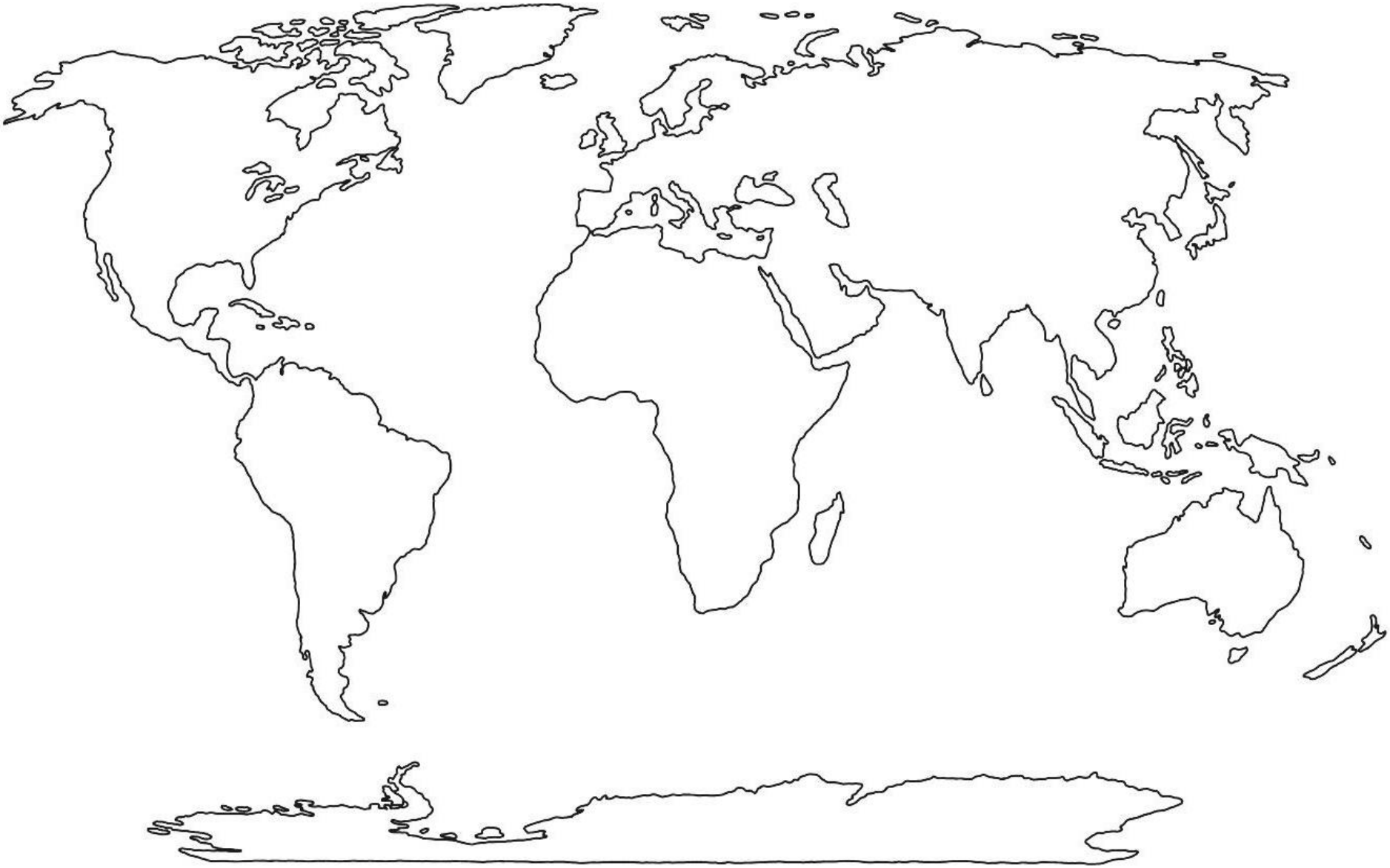

Copyright 2017. Blaine A. Helwig. All Rights Reserved

Part 2

United States Geography

This Section Contains:

1.) Northeastern States,
2.) Southern States,
3.) Great Plains States,
4.) Southwestern States,
5.) Pacific and Mountain States,
6.) Cumulative United States of America – 50 States

Copyright 2017. Blaine A. Helwig. All Rights Reserved

Northeastern States - Teacher Class Practice

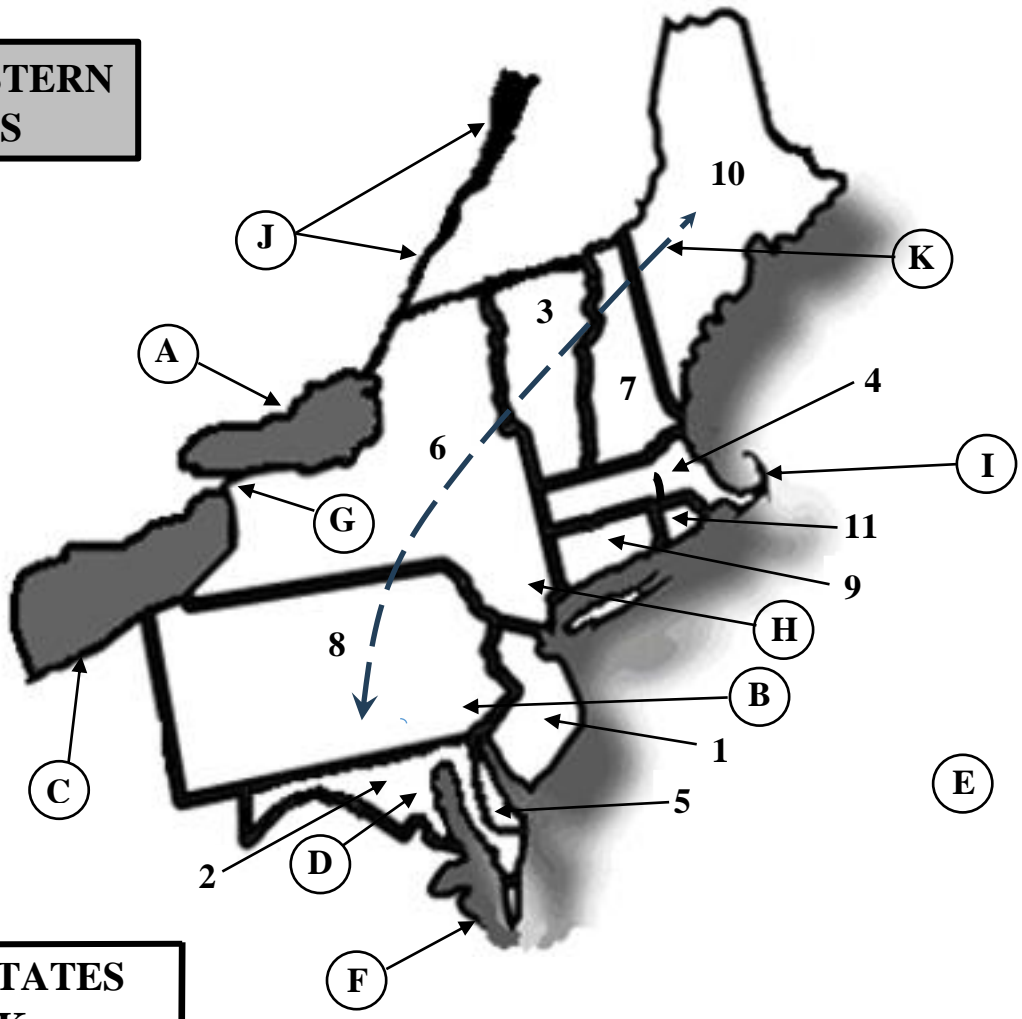

NORTHEASTERN STATES

CAPITOLS and STATES WORD BANK	
CAPITOLS	**STATES**
Albany	Connecticut
Annapolis	Delaware
Augusta	Maine
Boston	Maryland
Concord	Massachusetts
Dover	New Hampshire
Harrisburg	New Jersey
Hartford	New York
Montpellier	Pennsylvania
Providence	Rhode Island
Trenton	Vermont

Other Geographical Points of Interest

New York City — Niagara Falls

Philadelphia — Lake Erie

Atlantic Ocean — Lake Ontario

St. Lawrence River

Appalachian Mountains

Chesapeake Bay — Cape Cod

New England States — Washington, DC

Copyright 2017. Blaine A. Helwig. All Rights Reserved

SOLUTION **Northeastern States** - Teacher Class Practice SOLUTION

STATES AND CAPITOL WORD BANK	
STATES	**CAPITOLS**
Connecticut	Albany
Delaware	Annapolis
Maine	Augusta
Maryland	Boston
Massachusetts	Concord
New Hampshire	Dover
New Jersey	Harrisburg
New York	Hartford
Pennsylvania	Montpellier
Rhode Island	Providence
Vermont	Trenton

NORTHEASTERN STATES

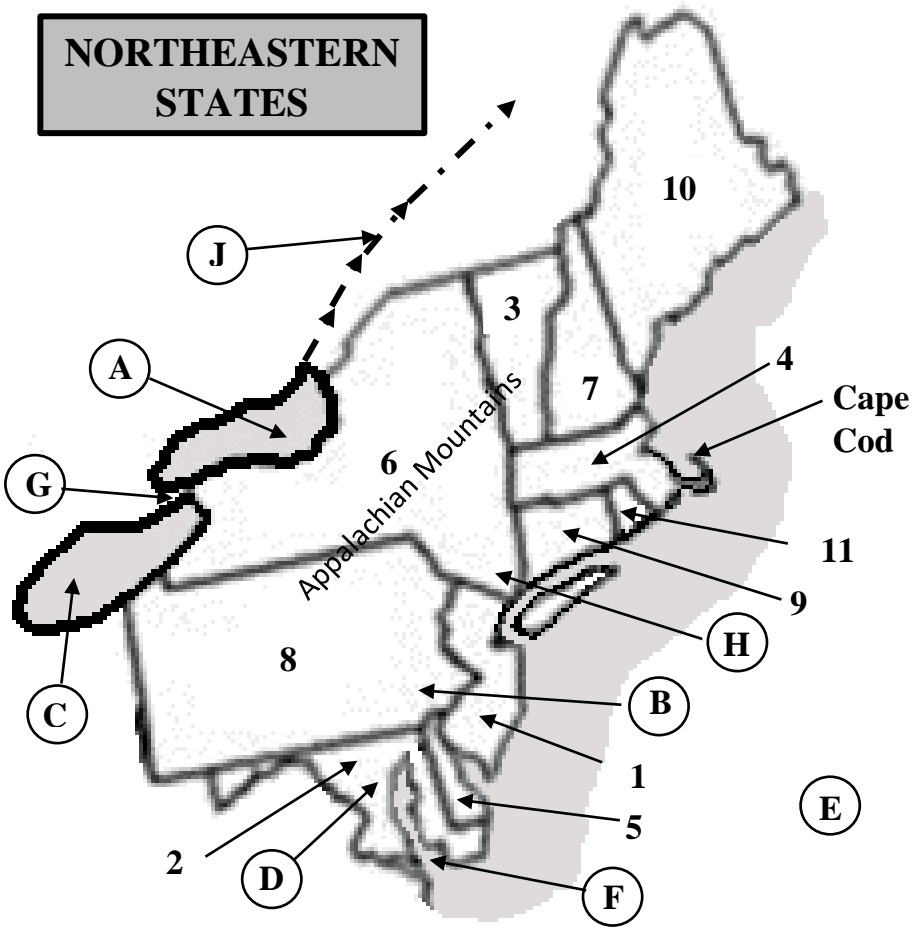

Capitol, State – Answer Box – Abbreviate the State Name, if necessary

1.) Trenton, New Jersey 2.) Annapolis, Maryland 3.) Montpellier, Vermont

4.) Boston, Massachusetts 5.) Dover, Delaware 6.) Albany, New York

7.) Concord, New Hampshire 8.) Harrisburg, Pennsylvania 9.) Harford, Connecticut

10.) Augusta, Maine 11.) Providence, Rhode Island

Other Geographical Points of Interest

Directions: Write the 'LETTER' in the space next to the City, Lake, River, Bay or Ocean.

New York City – H	Lake Erie – C	Philadelphia – B
Lake Ontario – A	St. Lawrence River - J	Niagara Falls – G
Chesapeake Bay – F	Washington, D.C – D	Atlantic Ocean – E

Copyright 2017. Blaine A. Helwig. All Rights Reserved

Northeastern States – *Student Practice Resource*

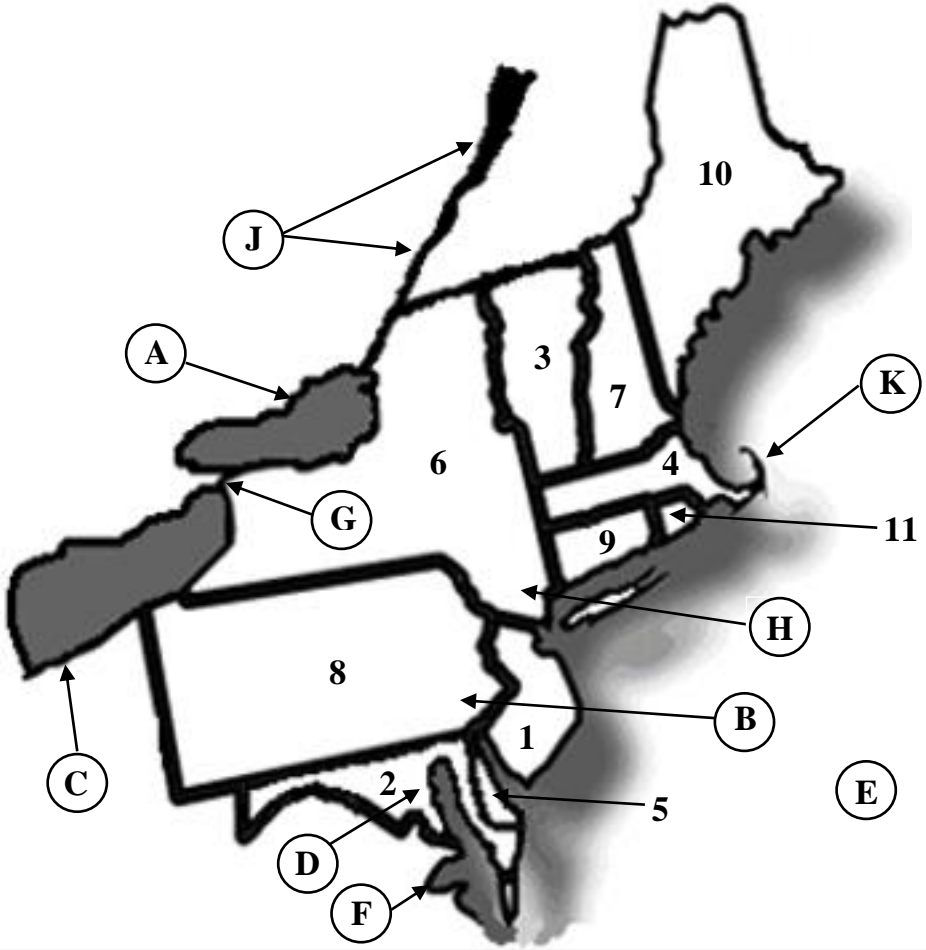

Directions: Write the Capitol and State Name on the line provided – use State abbreviations as needed. Use the 'word bank' below to assist with correct spellings. Also, write the **LETTER** next to the name in the *'Other Geographic Points of Interest'* Section below.

CAPITOL	STATE
1.)	
2.)	
3.)	
4.)	
5.)	
6.)	
7.)	
8.)	
9.)	
10.)	
11.)	

STATE NAMES: Connecticut (CT), Delaware (DE), Maine (ME), Maryland (MD), Massachusetts (MA), New Hampshire (NH), New Jersey (NJ), New York (NY), Pennsylvania (PA), Rhode Island (RI), Vermont (VT)

STATE CAPITOLS: Albany, Annapolis, Augusta, Boston, Concord, Dover, Harrisburg, Hartford, Montpelier, Providence, Trenton

Other Geographical Points of Interest

Directions: Write the 'LETTER' in the space next to the City, Lake, River, Cape, Bay or Ocean.

New York City – ____	**Lake Erie – ____**	**Philadelphia – ____**
Lake Ontario – ____	**St. Lawrence River - ____**	**Niagara Falls – ____**
Chesapeake Bay – ____	**Washington, D.C – ____**	**Atlantic Ocean – ____**
Cape Cod – ____	**Name** the 6 New England States: _____	

Copyright 2017. Blaine A. Helwig. All Rights Reserved

Northeastern States – *Student Practice Resource*

Answer Key

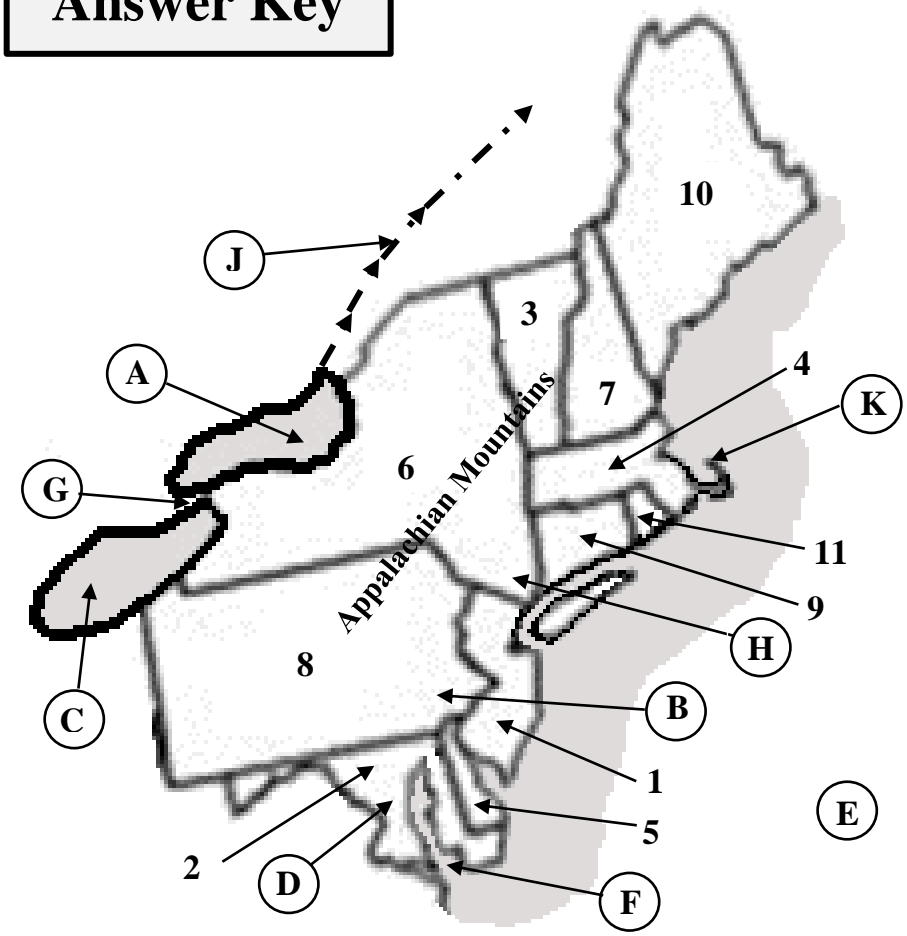

CAPITOL	STATE
1.) Trenton, New Jersey	
2.) Annapolis, Maryland	
3.) Montpelier, Vermont	
4.) Boston, Massachusetts	
5.) Dover, Delaware	
6.) Albany, New York	
7.) Concord, New Hampshire	
8.) Harrisburg, Pennsylvania	
9.) Hartford, Connecticut	
10.) Augusta, Maine	
11.) Providence, Rhode Island	

STATE NAMES: Connecticut, Delaware, Maine, Maryland, Massachusetts, New Hampshire, New Jersey, New York, Pennsylvania, Rhode Island, Vermont

STATE CAPITOLS: Albany, Annapolis, Augusta, Boston, Concord, Dover, Harrisburg, Hartford, Montpelier, Providence, Trenton

Other Geographical Points of Interest

Directions: Write the 'LETTER' in the space next to the City, Lake, River, Cape, Bay or Ocean.

New York City – *H*	**Lake Erie – *C***	**Philadelphia – *B***
Lake Ontario – *A*	**St. Lawrence River - *J***	**Niagara Falls – *G***
Chesapeake Bay – *F*	**Washington, D.C – *D***	**Atlantic Ocean – *E***
Cape Cod – *K*	**Name** the 6 New England States: ***ME, VT, NH, MA, RI, & CT***	

Copyright 2017. Blaine A. Helwig. All Rights Reserved

Northeastern States – Test

Name: _____

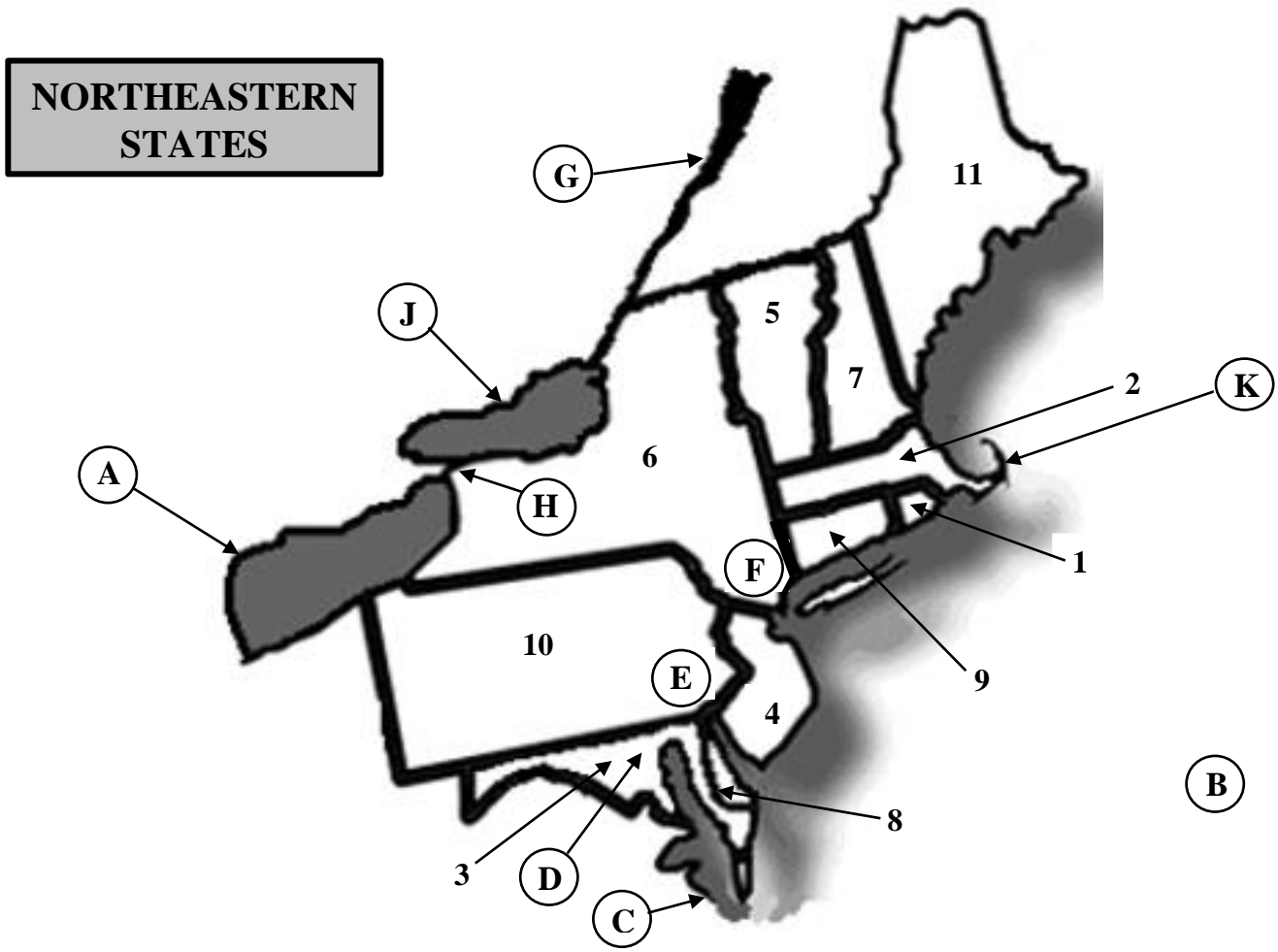

<u>Directions</u>: On the blanks provided, write the correct State and its capitol that match the numbers on the Northeast States Diagram. Use the Word Bank (Page 2 of 2) to assist you with correct spellings.

Write **the <u>Capitol Name</u>, <u>State Name</u> on the blank that matches the <u>number</u> on the map.**

1.) _____ **7.)** _____

2.) _____ **8.)** _____

3.) _____ **9.)** _____

4.) _____ **10.)** _____

5.) _____ **11.)** _____

6.) _____

Copyright 2017. Blaine A. Helwig. All Rights Reserved

Northeastern States – Test

Name: _____

Directions: Use the Word Bank, below, to assist you in the correct spellings of the names of the capitols and states on Page 1 of 2.

NORTHEASTERN STATES

STATES AND CAPITOL WORD BANK			
STATES		**CAPITOLS**	
Connecticut	New Jersey	Albany	Harrisburg
Delaware	New York	Annapolis	Hartford
Maine	Pennsylvania	Augusta	Montpellier
Maryland	Rhode Island	Boston	Providence
Massachusetts	Vermont	Concord	Trenton
New Hampshire		Dover	

Other Geographical Points of Interest

Directions: Use the map on Page 1 of 2, write the 'LETTER' in the BOX next to the name of the city, bay, ocean, river, lake or place of geographical interest.

1.) New York City ☐

2.) Lake Ontario ☐

3.) Washington, D.C. ☐

4.) Philadelphia ☐

5.) Lake Erie ☐

6.) Niagara Falls ☐

7.) Atlantic Ocean ☐

8.) St. Lawrence River ☐

9.) Chesapeake Bay ☐

10.) Cape Cod ☐

Write the 6 'New England' **States**: _____

_____

_____

Copyright 2017. Blaine A. Helwig. All Rights Reserved

Northeastern States – Test

SOLUTION

Name: _____

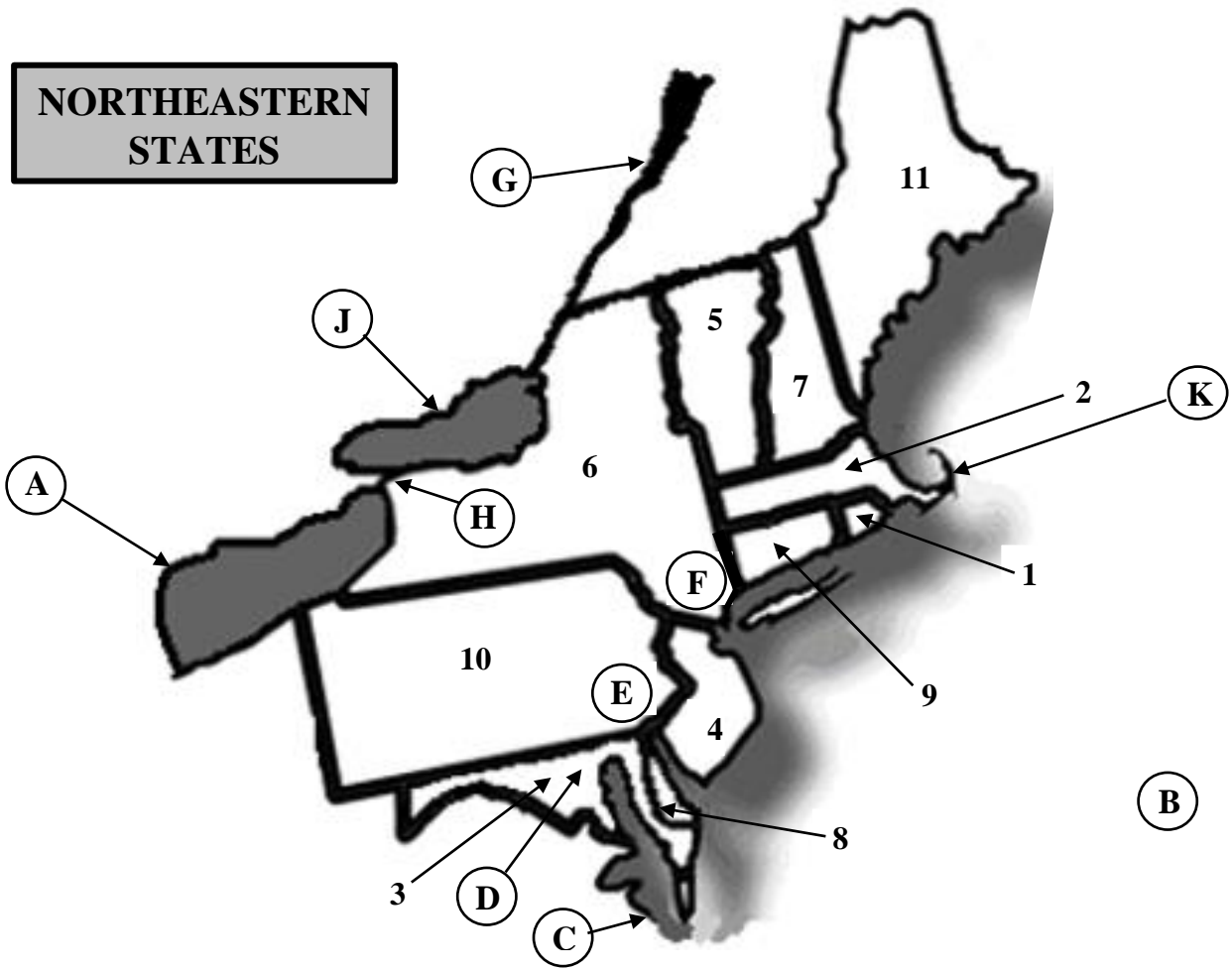

Directions: On the blanks provided, write the correct State and its capitol that match the numbers on the Northeast States Diagram. Use the Word Bank (Page 2 of 2) to assist you with correct spellings.

Write **the Capitol Name, State Name on the blank that matches the number on the map.**

1.) Providence, Rhode Island

2.) Boston, Massachusetts

3.) Annapolis, Maryland

4.) Newark, New Jersey

5.) Montpelier, Vermont

6.) Albany, New York

7.) Concord, New Hampshire

8.) Dover, Delaware

9.) Hartford, Connecticut

10.) Harrisburg, Pennsylvania

11.) Augusta, Maine

Copyright 2017. Blaine A. Helwig. All Rights Reserved

Northeastern States – Test

SOLUTION

Name: _____

Directions: **Use the Word Bank, below, to assist you in the correct spellings of the names of the capitols and states on Page 1 of 2.**

NORTHEASTERN STATES

STATES AND CAPITOL WORD BANK			
STATES		**CAPITOLS**	
Connecticut	New Jersey	Albany	Harrisburg
Delaware	New York	Annapolis	Hartford
Maine	Pennsylvania	Augusta	Montpellier
Maryland	Rhode Island	Boston	Providence
Massachusetts	Vermont	Concord	Trenton
New Hampshire		Dover	

Other Geographical Points of Interest

Directions: Use the map on Page 1 of 2, write the 'LETTER' in the BOX next to the name of the city, bay, ocean, river, lake or place of geographical interest.

1.) New York City **F**

2.) Lake Ontario **J**

3.) Washington, D.C. **D**

4.) Philadelphia **E**

5.) Lake Erie **A**

6.) Niagara Falls **H**

7.) Atlantic Ocean **B**

8.) St. Lawrence River **G**

9.) Chesapeake Bay **C**

10.) Cape Cod **K**

Write the 6 'New England' **States**: **Maine, New Hampshire, Vermont, Massachusetts, Rhode Island, Connecticut**

Copyright 2017. Blaine A. Helwig. All Rights Reserved

Southern States - Teacher Class Practice

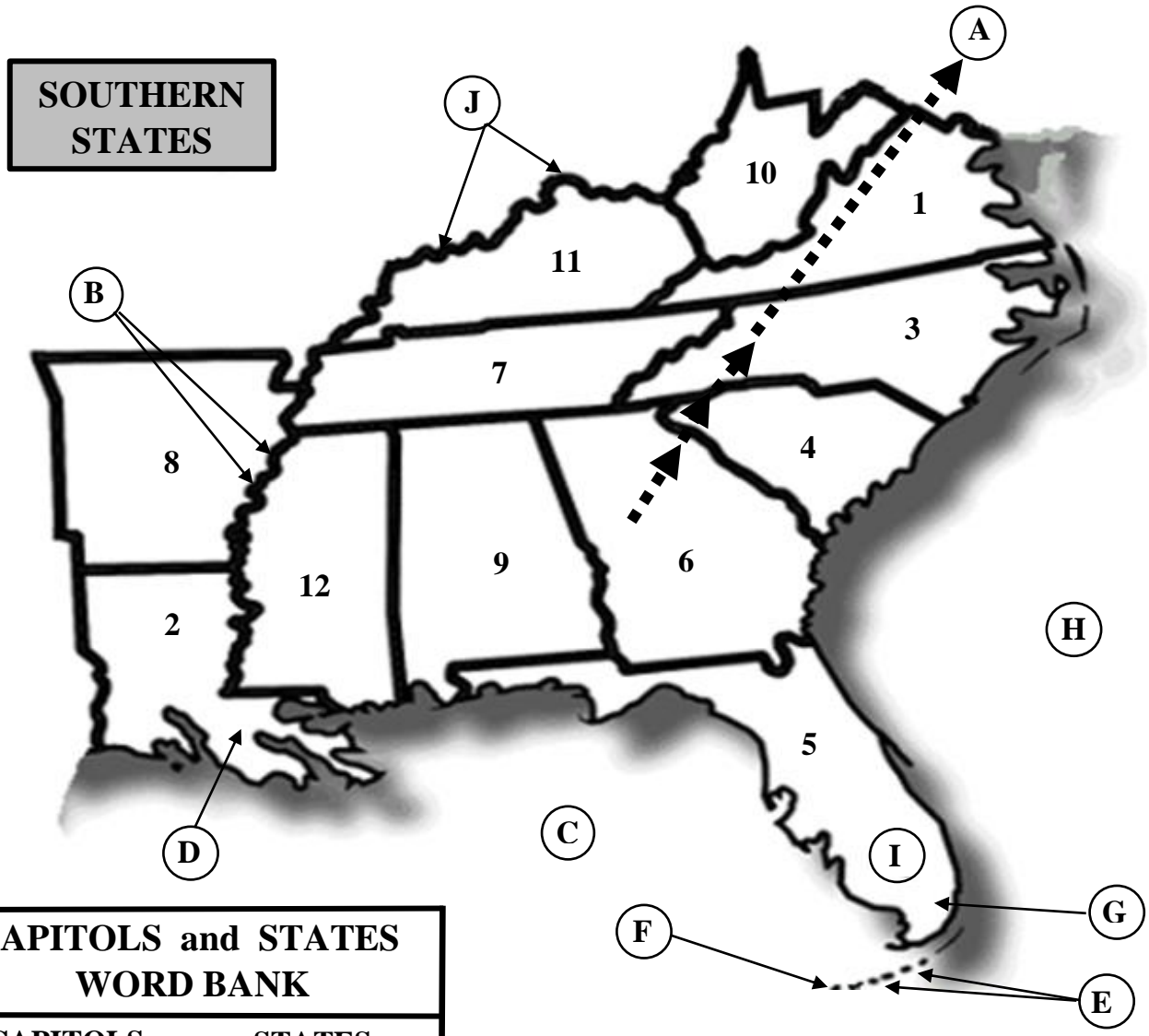

CAPITOLS and STATES WORD BANK	
CAPITOLS	**STATES**
Atlanta	Alabama
Baton Rouge	Arkansas
Columbia	Florida
Charleston	Georgia
Frankfort	Kentucky
Jackson	Louisiana
Little Rock	Mississippi
Montgomery	South Carolina
Nashville	North Carolina
Raleigh	Tennessee
Richmond	West Virginia

Other Geographical Points of Interest

Everglades	Miami
New Orleans	Key West
Atlantic Ocean	Ohio River

Mississippi River

Appalachian Mountains

Gulf of Mexico

Florida Keys

Copyright 2017. Blaine A. Helwig. All Rights Reserved

SOLUTION **Southern States - Teacher Class Practice** SOLUTION

SOUTHERN STATES

CAPITOLS and STATES Word Bank			
CAPITOLS		**STATES**	
Atlanta	Little Rock	Alabama	Mississippi
Baton Rouge	Montgomery	Arkansas	South Carolina
Columbia	Nashville	Florida	North Carolina
Charleston	Raleigh	Georgia	Tennessee
Frankfort	Richmond	Kentucky	West Virginia
Jackson	Tallahassee	Louisiana	Virginia

Capitol, State – Answer Box – Abbreviate the State Name, if necessary

1.) Richmond, Virginia
2.) Baton Rouge, Louisiana
3.) Raleigh, North Carolina
4.) Columbia, South Carolina
5.) Tallahassee, Florida
6.) Atlanta, Georgia
7.) Nashville, Tennessee
8.) Little Rock, Arkansas
9.) Montgomery, Alabama
10.) Charleston, West Virginia
11.) Frankfort, Kentucky
12.) Jackson, Mississippi

Other Geographical Points of Interest

Directions: Write the 'LETTER' in the space next to the City, Key, Lake, River, Bay or Ocean.

Appalachian Mts. – A
New Orleans – D
Florida Keys – E
Ohio River – J
Mississippi River - B
Gulf of Mexico – C
Key West – F
Everglades – I
Atlantic Ocean – H
Miami – G

Copyright 2017. Blaine A. Helwig. All Rights Reserved

Southern States – *Student Practice Resource*

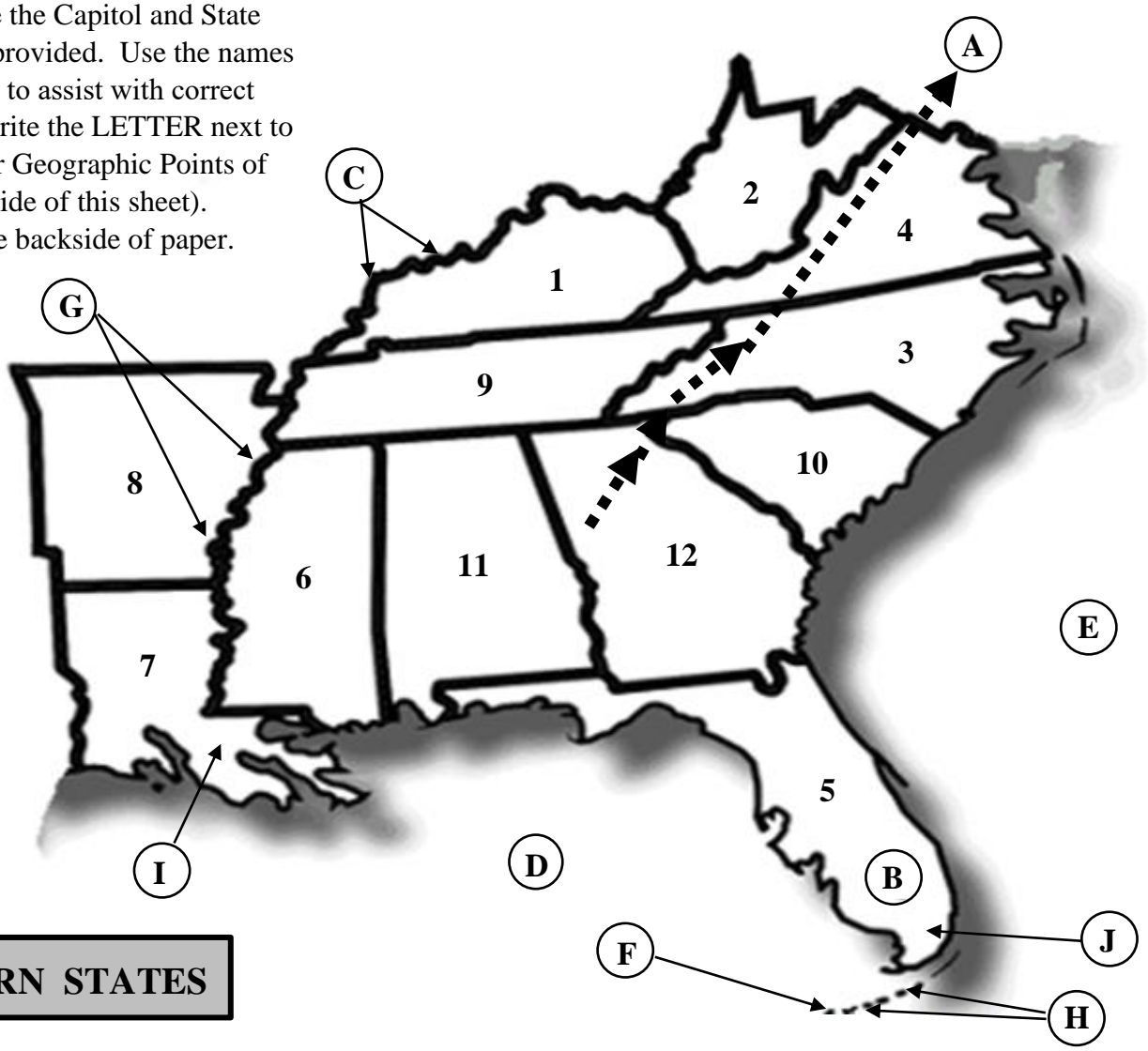

Directions: Write the Capitol and State Name on the line provided. Use the names in the 'word bank' to assist with correct spellings. Also, write the LETTER next to the name of 'Other Geographic Points of Interest' (on backside of this sheet). Answers are on the backside of paper.

SOUTHERN STATES

CAPITOL and STATE Word Bank

STATE CAPITOLS: Atlanta, Baton Rouge, Charleston, Columbia, Frankfort, Jackson, Little Rock, Montgomery, Nashville, Raleigh, Richmond, Tallahassee

STATE NAMES: Alabama (AL), Arkansas (AR), Florida (FL), Georgia (GA), Kentucky (KY), Louisiana (La), Mississippi (MS), South Carolina (SC), North Carolina (NC), Tennessee (TN), Virginia (VA), West Virginia (WV)

Capitol, State – Answer Box – Abbreviate the State Name, if Needed. Or, Write Directly on Map

1.) _____	**2.)** _____	**3.)** _____
4.) _____	**5.)** _____	**6.)** _____
7.) _____	**8.)** _____	**9.)** _____
10.) _____	**11.)** _____	**12.)** _____

Copyright 2017. Blaine A. Helwig. All Rights Reserved

Southern States – *Student Practice Resource*

Student Answer Box for Other Geographical Points of Interest

Directions: Write the 'LETTER' in the space next to the City, Key, River, Gulf, or Ocean.

Florida Keys – ____	**Ohio River – ____**	**Appalachian Mountains – ____**
Gulf of Mexico – ____	**Mississippi River – ____**	**Miami – ____**
Key West – ____	**New Orleans – ____**	**Atlantic Ocean – ____**
Everglades – ____		

ANSWER KEY

Capitol and State Answer Box

1.) Frankfort, Kentucky	**2.) Charleston, W. Virginia**	**3.) Raleigh, N. Carolina**
4.) Richmond, Virginia	**5.) Tallahassee, Florida**	**6.) Jackson, Mississippi**
7.) Baton Rouge, Louisiana	**8.) Little Rock, Arkansas**	**9.) Nashville, Tennessee**
10.) Columbia, S. Carolina	**11.) Montgomery, Alabama**	**12.) Atlanta, Georgia**

ANSWER KEY

Other Geographical Points of Interest

Directions: Write the 'LETTER' in the space next to the City, Key, Mountains, River, Gulf, or Ocean.

Florida Keys – *H*	**Ohio River – *C***	**Appalachian Mountains – *A***
Gulf of Mexico – *D*	**Mississippi River – *G***	**Miami – *J***
Key West – *F*	**New Orleans – *I***	**Atlantic Ocean – *E***
Everglades – *B*		

Copyright 2017. Blaine A. Helwig. All Rights Reserved

Southern States – Test

Name: _____

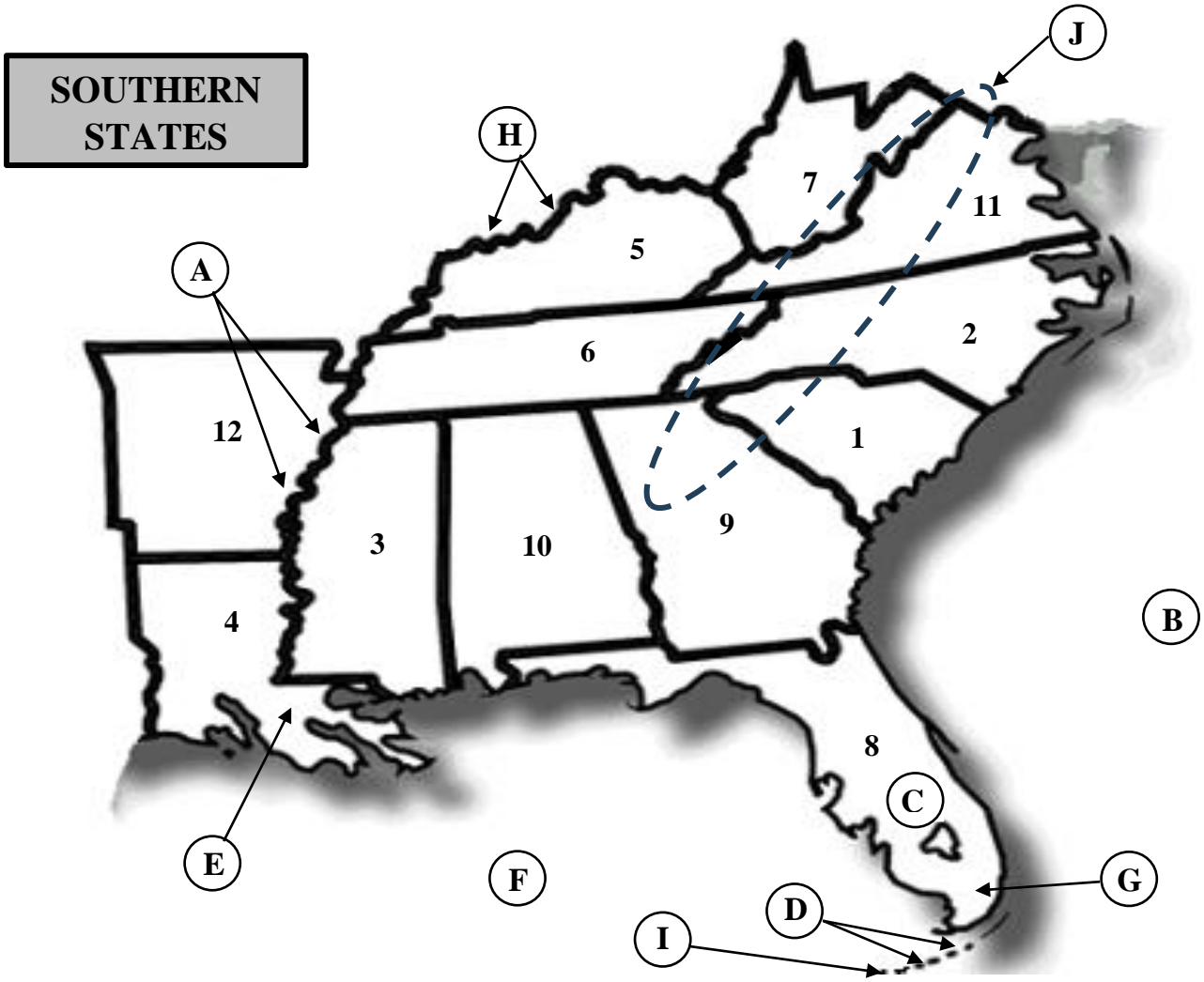

Directions: On the blanks provided, write the correct state and its capitol that match the numbers on the Southern States Diagram. Use the Word Bank (Page 2 of 2) to assist you with correct spellings.

Write **the Capitol Name, State Name on the blank that matches the number on the map.**

1.) _____

2.) _____

3.) _____

4.) _____

5.) _____

6.) _____

7.) _____

8.) _____

9.) _____

10.) _____

11.) _____

12.) _____

Copyright 2017. Blaine A. Helwig. All Rights Reserved

Southern States – Test

Name: _____

Directions: Use the Word Bank, below, to assist you in the correct spellings of the names of the capitols and states on Page 1 of 2.

SOUTHERN STATES

CAPITOLS and STATES Word Bank			
CAPITOLS		**STATES**	
Atlanta	Little Rock	Alabama	Mississippi
Baton Rouge	Montgomery	Arkansas	South Carolina
Columbia	Nashville	Florida	North Carolina
Charleston	Raleigh	Georgia	Tennessee
Frankfort	Richmond	Kentucky	West Virginia
Jackson	Tallahassee	Louisiana	Virginia

Other Geographical Points of Interest

Directions: Use the map on Page 1 of 2, write the 'LETTER' in the BOX next to the name of the city, bay, ocean, river, key, lake or place of geographical interest.

1.) Miami ☐

2.) Everglades ☐

3.) New Orleans ☐

4.) Mississippi River ☐

5.) Ohio River ☐

6.) Atlantic Ocean ☐

7.) Gulf of Mexico ☐

8.) Florida Keys ☐

9.) Appalachian Mountains ☐

10.) Key West ☐

Copyright 2017. Blaine A. Helwig. All Rights Reserved

Southern States – Test

SOLUTION

Name: _____

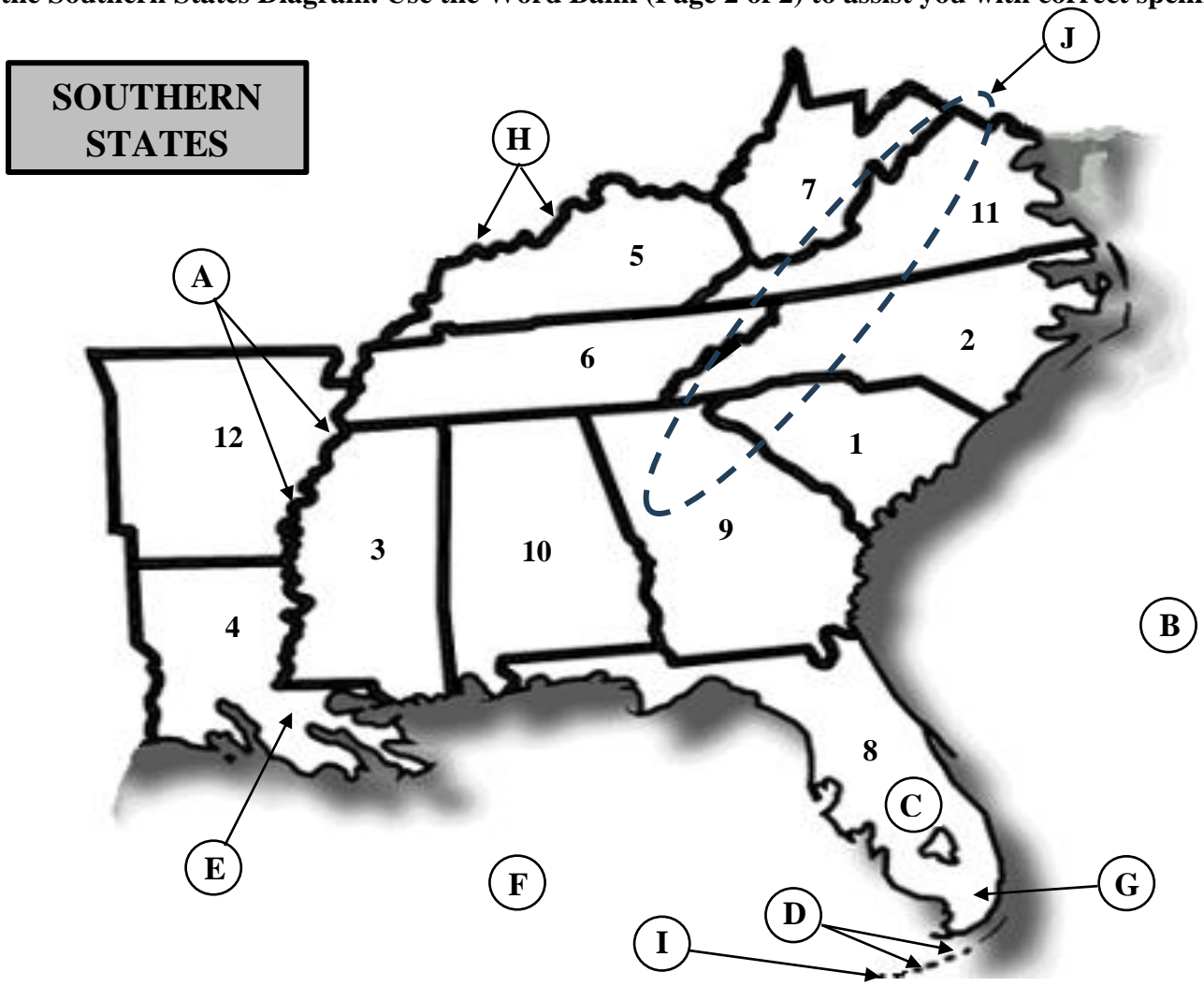

Directions: On the blanks provided, write the correct State and its capitol that match the numbers on the Southern States Diagram. Use the Word Bank (Page 2 of 2) to assist you with correct spellings.

Write **the Capitol Name, State Name on the blank that matches the number on the map.**

1.) Columbia, South Carolina

2.) Raleigh, North Carolina

3.) Jackson, Mississippi

4.) Baton Rouge, Louisiana

5.) Frankfort, Kentucky

6.) Nashville, Tennessee

7.) Charleston, West Virginia

8.) Tallahassee, Florida

9.) Atlanta, Georgia

10.) Montgomery, Alabama

11.) Richmond, Virginia

12.) Little Rock, Arkansas

Copyright 2017. Blaine A. Helwig. All Rights Reserved

Southern States – Test

Name: _____

Directions: Use the Word Bank, below, to assist you in the correct spellings of the names of the capitols and states on Page 1 of 2.

SOUTHERN STATES

CAPITOLS and STATES Word Bank			
CAPITOLS		**STATES**	
Atlanta	Little Rock	Alabama	Mississippi
Baton Rouge	Montgomery	Arkansas	South Carolina
Columbia	Nashville	Florida	North Carolina
Charleston	Raleigh	Georgia	Tennessee
Frankfort	Richmond	Kentucky	West Virginia
Jackson	Tallahassee	Louisiana	Virginia

Other Geographical Points of Interest

Directions: Use the map on Page 1 of 2, write the 'LETTER' in the BOX next to the name of the city, bay, ocean, river, key, lake or place of geographical interest.

1.) Miami [G]

2.) Everglades [C]

3.) New Orleans [E]

4.) Mississippi River [A]

5.) Ohio River [H]

6.) Atlantic Ocean [B]

7.) Gulf of Mexico [F]

8.) Florida Keys [D]

9.) Key West [I]

10.) Appalachian Mountains [J]

Copyright 2017. Blaine A. Helwig. All Rights Reserved

GREAT PLAINS States – *Teacher Class Practice*

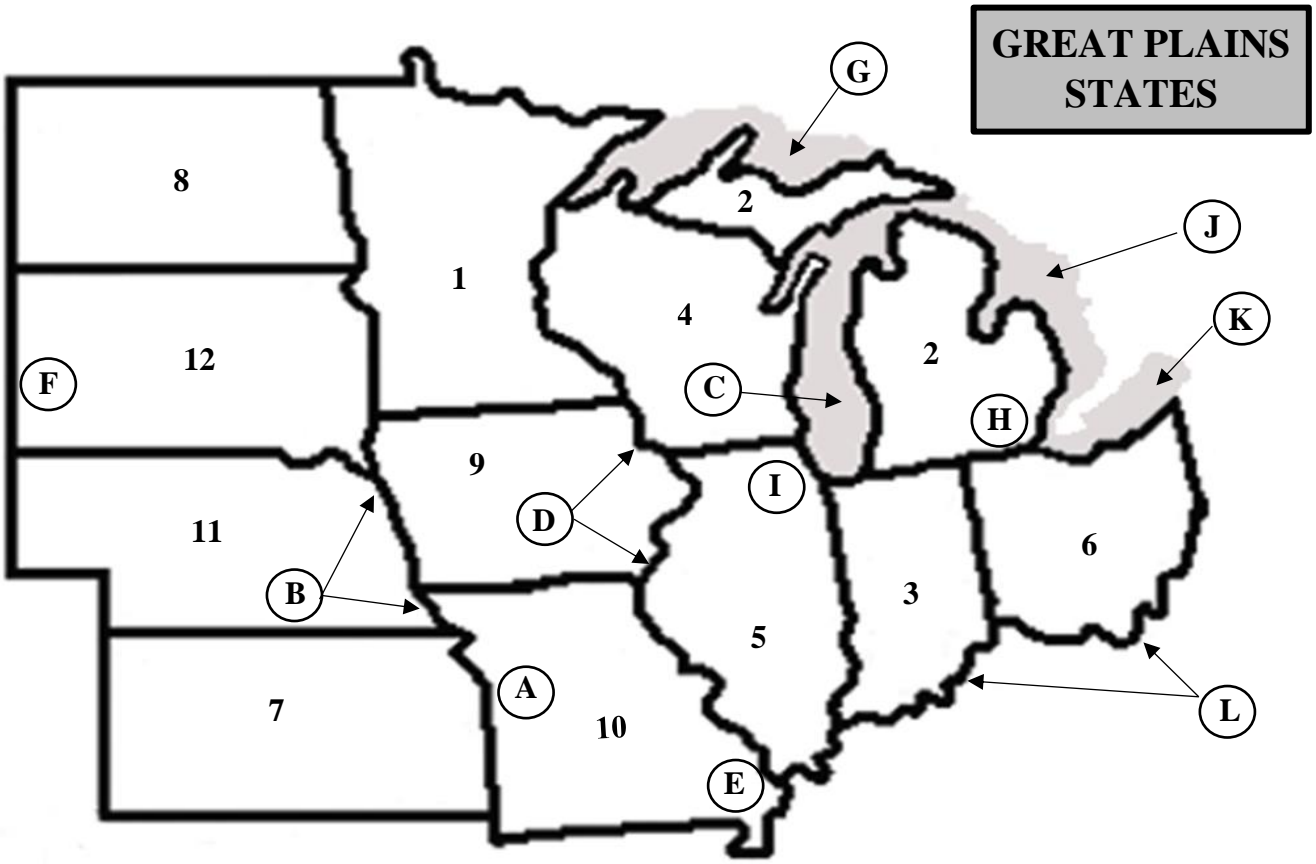

CAPITOLS and STATES Word Bank			
CAPITOLS		**STATES**	
Bismarck	Lincoln	Indiana	Missouri
Columbus	Madison	Illinois	Nebraska
Des Moines	Pierre	Iowa	North Dakota
Jefferson City	Springfield	Kansas	Ohio
Indianapolis	St. Paul	Michigan	South Dakota
Lansing	Topeka	Minnesota	Wisconsin

Other Geographical Points of Interest

Kansas City **St. Louis** **Lake Superior** **Detroit** **Mississippi River** **Missouri River**

Mount Rushmore **Lake Huron** **Lake Erie** **Chicago** **Ohio River** **Lake Michigan**

Copyright 2017. Blaine A. Helwig. All Rights Reserved

GREAT PLAINS States - Teacher Class Practice

SOLUTION

GREAT PLAINS STATES

SOLUTION

CAPITOL and STATE Word Bank

STATE CAPITOLS: Bismarck, Columbus, Des Moines, Jefferson City, Indianapolis, Lansing, Lincoln, Madison, Pierre, Springfield, St. Paul, Topeka

STATE NAMES: Indiana (IN), Illinois (IL), Iowa (IA), Kansas (KS), Michigan (MI), Minnesota (MN), Missouri (MO), Nebraska (NE), North Dakota (ND), Ohio (OH), South Dakota (SD), Wisconsin (WI)

Capitol and State Answer Box – Abbreviate as needed for the State Names

1.) St. Paul, Minnesota	2.) Lansing, Michigan	3.) Indianapolis, Indiana
4.) Madison, Wisconsin	5.) Springfield, Illinois	6.) Columbus, Ohio
7.) Topeka, Kansas	8.) Bismarck, N. Dakota	9.) Des Moines, Iowa
10.) Jefferson City, Missouri	11.) Lincoln, Nebraska	12.) Pierre, South Dakota

Other Geographical Points of Interest

Directions: Use the map on Page 1 of 2, write the 'LETTER' in the BOX next to the name of the city, bay, lake, ocean, river, key, lake or monument.

1.)	Chicago	*I*	7.)	Lake Superior	*G*
2.)	Mount Rushmore	*F*	8.)	Lake Huron	*J*
3.)	Kansas City	*A*	9.)	Lake Erie	*K*
4.)	St. Louis	*E*	10.)	Mississippi River	*D*
5.)	Detroit	*H*	11.)	Ohio River	*L*
6.)	Lake Michigan	*C*	12.)	Missouri River	*B*

Copyright 2017. Blaine A. Helwig. All Rights Reserved

GREAT PLAINS States – *Student Practice Resource*

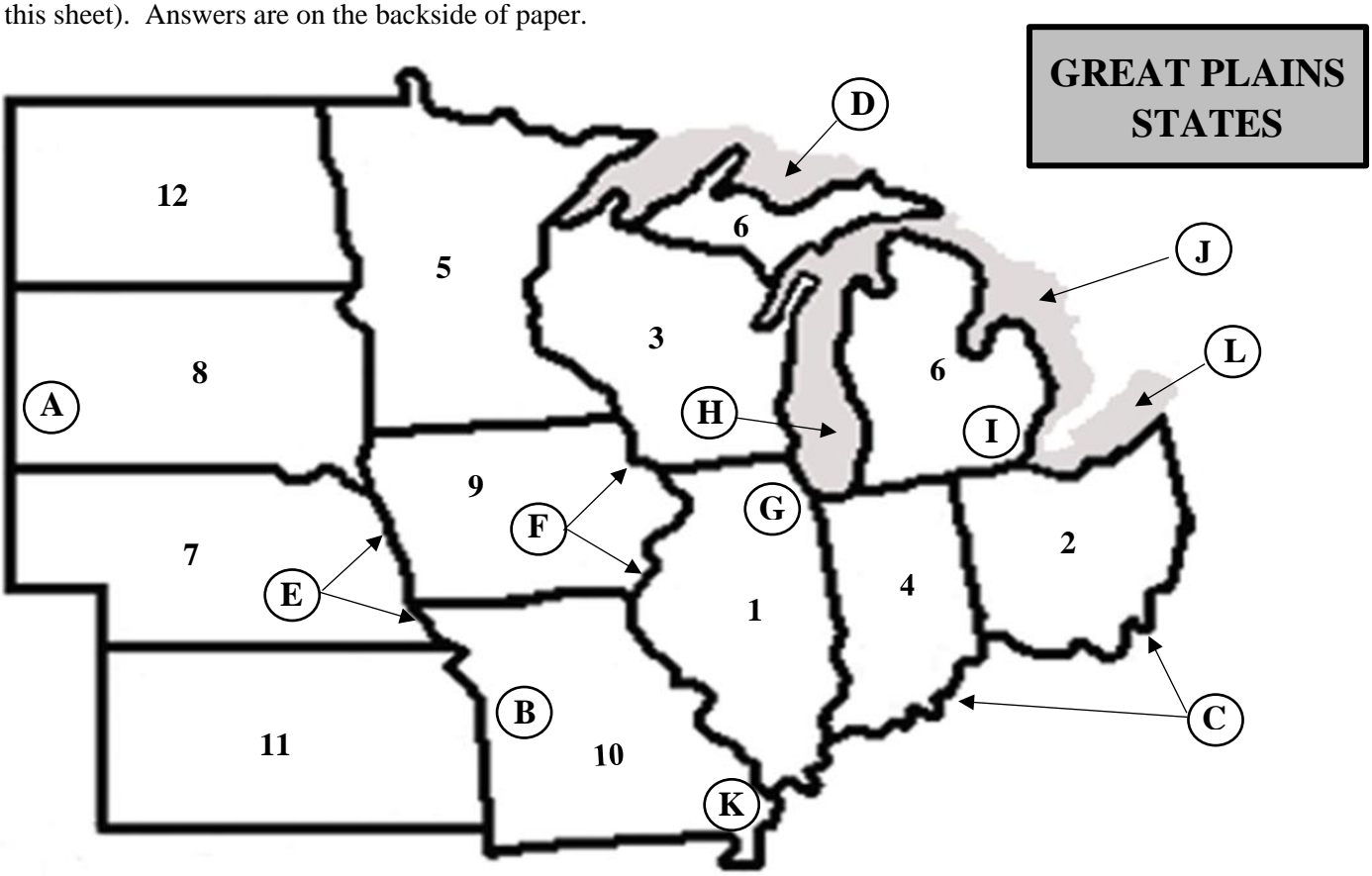

Directions: Write the Capitol and State Name on the line provided. Use the names in the 'word bank' to assist with correct spellings. Also, write the LETTER next to the name of 'Other Geographic Points of Interest' (on backside of this sheet). Answers are on the backside of paper.

CAPITOL and STATE Word Bank

STATE CAPITOLS: Bismarck, Columbus, Des Moines, Jefferson City, Indianapolis, Lansing, Lincoln, Madison, Pierre, Springfield, St. Paul, Topeka

STATE NAMES: Indiana (IN), Illinois (IL), Iowa (IA), Kansas (KS), Michigan (MI), Minnesota (MN), Missouri (MO), Nebraska (NE), North Dakota (ND), Ohio (OH), South Dakota (SD), Wisconsin (WI)

Capitol, State – Answer Box – Abbreviate the State Name, if Needed. Or, Write Directly on Map

1.) _____	**2.)** _____	**3.)** _____
4.) _____	**5.)** _____	**6.)** _____
7.) _____	**8.)** _____	**9.)** _____
10.) _____	**11.)** _____	**12.)** _____

Copyright 2017. Blaine A. Helwig. All Rights Reserved

GREAT PLAINS States – *Student Practice Resource*

Other Geographical Points of Interest

Directions: Use the map on other side of paper to write the 'LETTER' in the BOX next to the name of the city, bay, lake, ocean, river, key, lake or monument.

1.)	Chicago		7.)	Lake Superior	
2.)	Mount Rushmore		8.)	Lake Huron	
3.)	Kansas City		9.)	Lake Erie	
4.)	St. Louis		10.)	Mississippi River	
5.)	Detroit		11.)	Ohio River	
6.)	Lake Michigan		12.)	Missouri River	

Capitol, State – Answer Box – Abbreviate the State Name, if Needed. Or, Write Directly on Map

1.) Springfield, Illinois	2.) Columbus, Ohio	3.) Madison, Wisconsin
4.) Indianapolis, Indiana	5.) St. Paul, Minnesota	6.) Lansing, Michigan
7.) Lincoln, Nebraska	8.) Pierre, South Dakota	9.) Des Moines, Iowa
10.) Jefferson City, Missouri	11.) Topeka, Kansas	12.) Bismarck, N. Dakota

ANSWER KEY: Other Geographical Points of Interest

1.)	Chicago	G	7.)	Lake Superior	D
2.)	Mount Rushmore	A	8.)	Lake Huron	J
3.)	Kansas City	B	9.)	Lake Erie	L
4.)	St. Louis	K	10.)	Mississippi River	F
5.)	Detroit	I	11.)	Ohio River	C
6.)	Lake Michigan	H	12.)	Missouri River	E

Copyright 2017. Blaine A. Helwig. All Rights Reserved

GREAT PLAINS States – Test

Name: _____

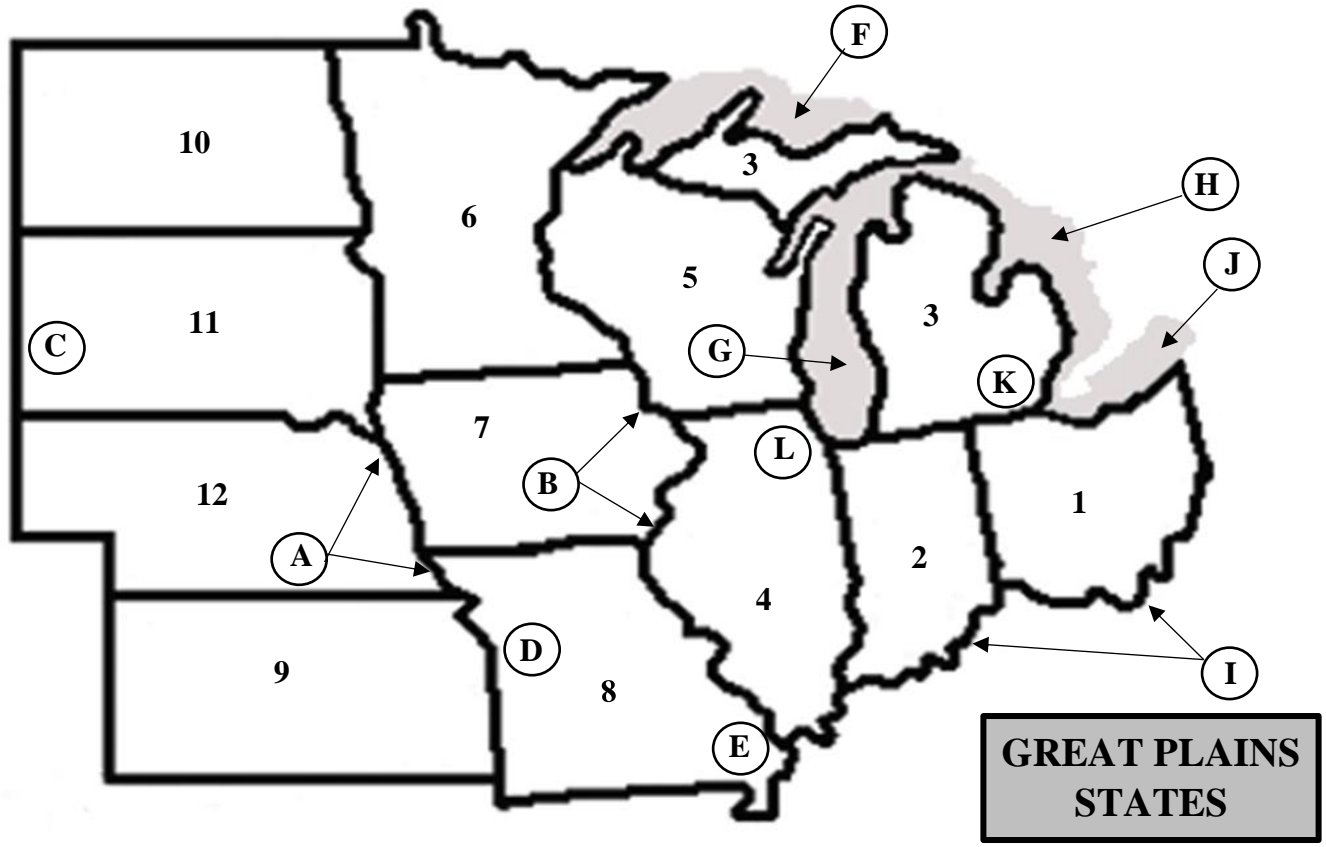

<u>Directions</u>: On the blanks provided, write the correct State and its Capitol that match the numbers on the Great Plains Map below. Use the Word Bank to assist you with correct spellings. Also, match the LETTERS on the Other Geographical Points of Interest on the backside of this page.

<u>CAPITOL and STATE Word Bank</u>

<u>STATE CAPITOLS:</u> Bismarck, Columbus, Des Moines, Jefferson City, Indianapolis, Lansing, Lincoln, Madison, Pierre, Springfield, St. Paul, Topeka

<u>STATE NAMES:</u> Indiana (IN), Illinois (IL), Iowa (IA), Kansas (KS), Michigan (MI), Minnesota (MN), Missouri (MO), Nebraska (NE), North Dakota (ND), Ohio (OH), South Dakota (SD), Wisconsin (WI)

Capitol and State Answer Box – Abbreviate as needed for the State Names

1.) _____	**2.)** _____	**3.)** _____
4.) _____	**5.)** _____	**6.)** _____
7.) _____	**8.)** _____	**9.)** _____
10.) _____	**11.)** _____	**12.)** _____

Copyright 2017. Blaine A. Helwig. All Rights Reserved

GREAT PLAINS States – Test

Name: _____

<u>Directions</u>: Place the correct LETTER after the name of the geographical interest shown on Page 1 on the map of the Great Plains. Use the Word Bank, below, to assist you in the correct spellings of the names of the capitols and states on Page 1 of 2.

GREAT PLAINS STATES

CAPITOLS and STATES Word Bank			
CAPITOLS		**STATES**	
Bismarck	Lincoln	Indiana	Missouri
Columbus	Madison	Illinois	Nebraska
Des Moines	Pierre	Iowa	North Dakota
Jefferson City	Springfield	Kansas	Ohio
Indianapolis	St. Paul	Michigan	South Dakota
Lansing	Topeka	Minnesota	Wisconsin

Other Geographical Points of Interest

Directions: Use the map on Page 1 of 2, write the 'LETTER' in the BOX next to the name of the city, bay, lake, ocean, river, key, lake or monument.

1.) Chicago ☐

2.) Mount Rushmore ☐

3.) Kansas City ☐

4.) St. Louis ☐

5.) Detroit ☐

6.) Lake Michigan ☐

7.) Lake Superior ☐

8.) Lake Huron ☐

9.) Lake Erie ☐

10.) Mississippi River ☐

11.) Ohio River ☐

12.) Missouri River ☐

Copyright 2017. Blaine A. Helwig. All Rights Reserved

GREAT PLAINS States – Test

SOLUTION

Name: _____

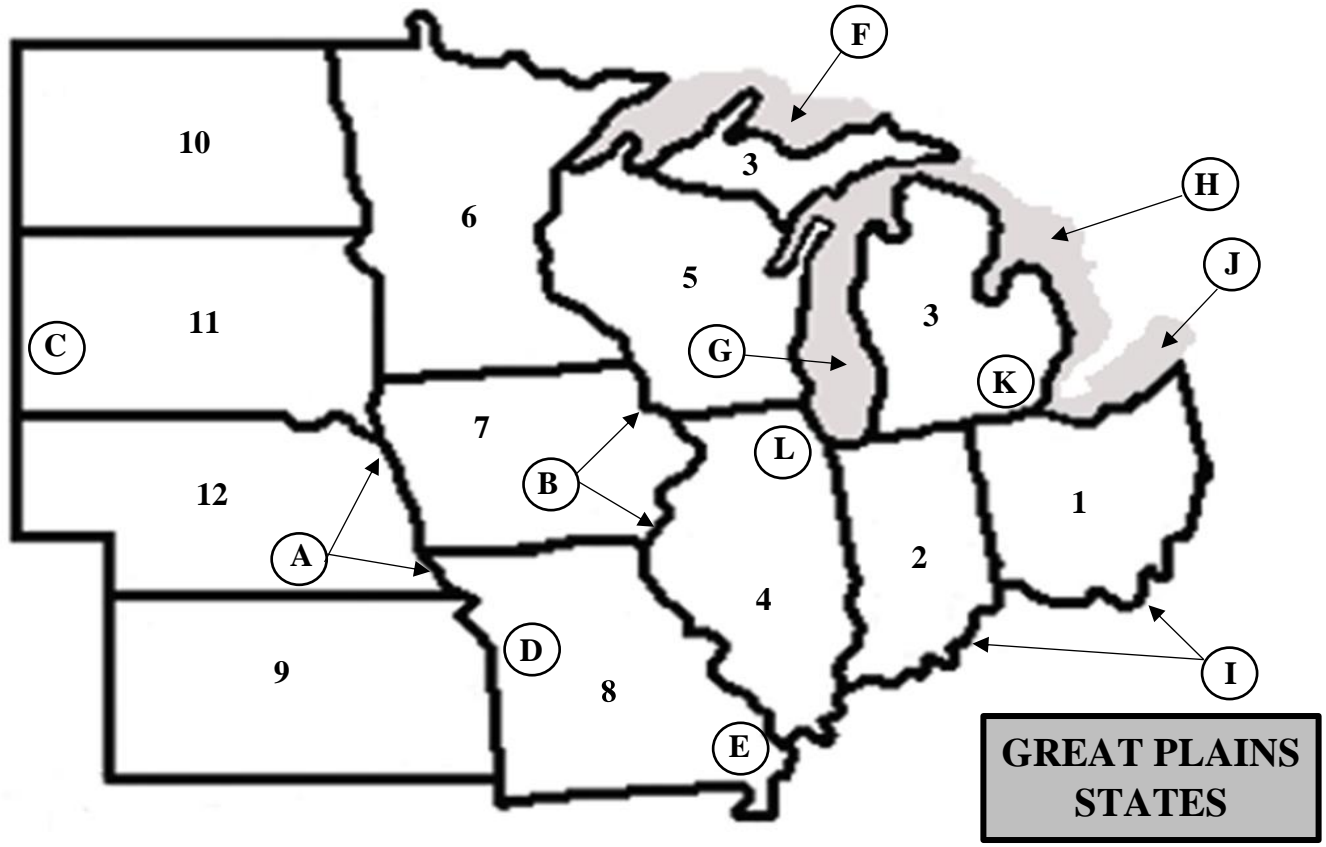

Directions: On the blanks provided, write the correct State and its Capitol that match the numbers on the Great Plains Map below. Use the Word Bank to assist you with correct spellings. Also, match the LETTERS on the Other Geographical Points of Interest on the backside of this page.

CAPITOL and STATE Word Bank

STATE CAPITOLS: Bismarck, Columbus, Des Moines, Jefferson City, Indianapolis, Lansing, Lincoln, Madison, Pierre, Springfield, St. Paul, Topeka

STATE NAMES: Indiana (IN), Illinois (IL), Iowa (IA), Kansas (KS), Michigan (MI), Minnesota (MN), Missouri (MO), Nebraska (NE), North Dakota (ND), Ohio (OH), South Dakota (SD), Wisconsin (WI)

Capitol and State Answer Box – Abbreviate as needed for the State Names

1.) Columbus, Ohio	2.) Indianapolis, Indiana	3.) Lansing, Michigan
4.) Springfield, Illinois	5.) Madison, Wisconsin	6.) St. Paul, Minnesota
7.) Des Moines, Iowa	8.) Jefferson City, Missouri	9.) Topeka, Kansas
10.) Bismarck, N. Dakota	11.) Pierre, South Dakota	12.) Lincoln, Nebraska

Copyright 2017. Blaine A. Helwig. All Rights Reserved

GREAT PLAINS States – Test

SOLUTION

Name: _____

Directions: Place the correct LETTER after the name of the geographical interest shown on Page 1 on the map of the Great Plains. Use the Word Bank, below, to assist you in the correct spellings of the names of the capitols and states on Page 1 of 2.

GREAT PLAINS STATES

CAPITOLS and STATES Word Bank			
CAPITOLS		**STATES**	
Bismarck	Lincoln	Indiana	Missouri
Columbus	Madison	Illinois	Nebraska
Des Moines	Pierre	Iowa	North Dakota
Jefferson City	Springfield	Kansas	Ohio
Indianapolis	St. Paul	Michigan	South Dakota
Lansing	Topeka	Minnesota	Wisconsin

Other Geographical Points of Interest

Directions: Use the map on Page 1 of 2, write the 'LETTER' in the BOX next to the name of the city, bay, lake, ocean, river, key, lake or monument.

1.) Chicago **L**

2.) Mount Rushmore **C**

3.) Kansas City **D**

4.) St. Louis **E**

5.) Detroit **K**

6.) Lake Michigan **G**

7.) Lake Superior **F**

8.) Lake Huron **H**

9.) Lake Erie **J**

10.) Mississippi River **B**

11.) Ohio River **I**

12.) Missouri River **A**

Copyright 2017. Blaine A. Helwig. All Rights Reserved

SOUTHWEST States – *Teacher Class Practice*

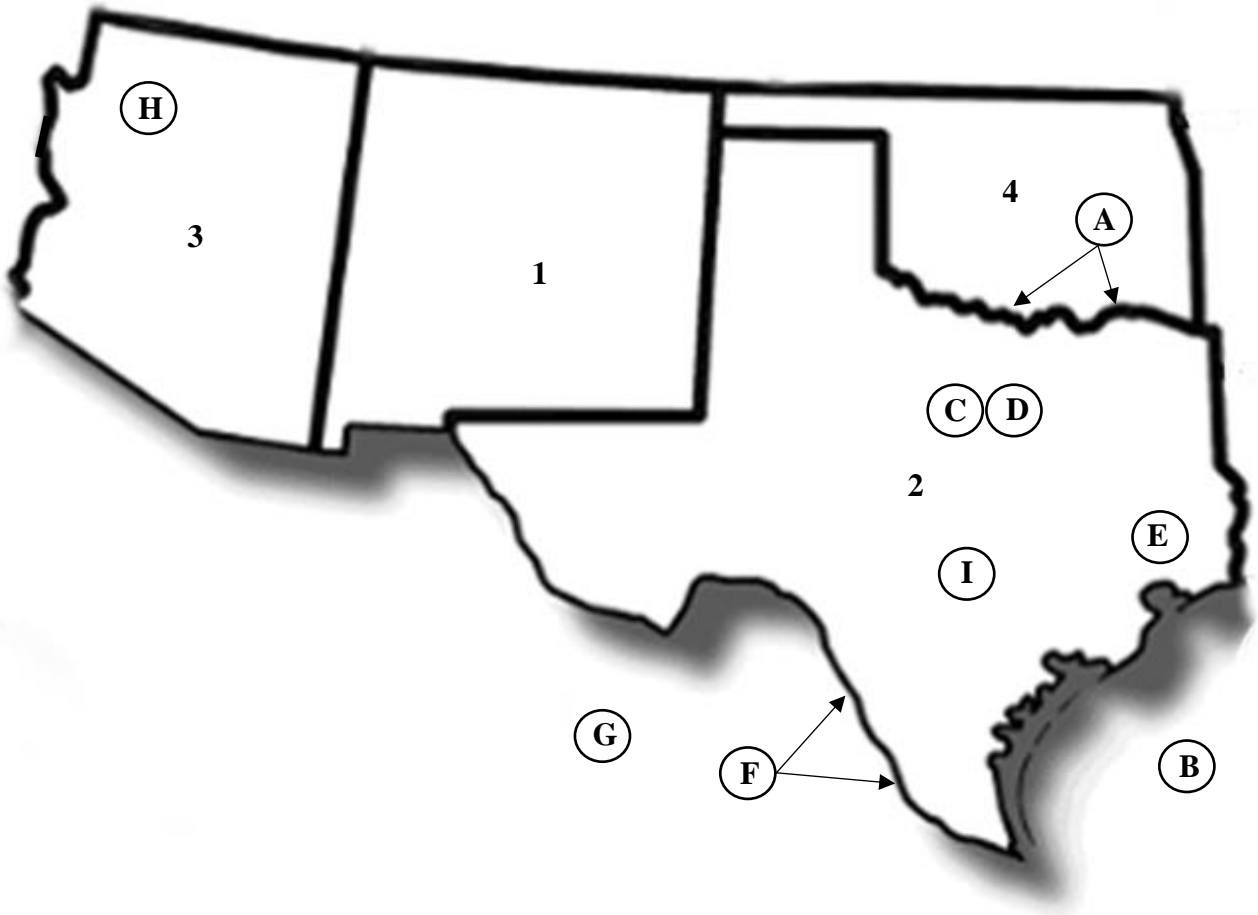

SOUTHWEST STATES

Other Geographical Points of Interest

Rio Grande River

Dallas

Grand Canyon

Houston

San Antonio

Red River

Mexico

Fort Worth

Gulf of Mexico

CAPITOL and STATE Word Bank	
CAPITOLS	**STATES**
Austin	Arizona
Oklahoma City	New Mexico
Phoenix	Oklahoma
Santa Fe	Texas

Copyright 2017. Blaine A. Helwig. All Rights Reserved

SOLUTION **Southwest States** - Teacher Class Practice SOLUTION

SOUTHWEST STATES

CAPITOLS and STATES Word Bank			
CAPITOLS		**STATES**	
Austin	Oklahoma City	Arizona	Oklahoma
Phoenix	Santa Fe	New Mexico	Texas

Capitol and State Answer Box – Abbreviate as needed for the State Names

1.) Santa Fe, New Mexico 2.) Austin, Texas 3.) Phoenix, Arizona

4.) Oklahoma City, Oklahoma

Other Geographical Points of Interest

Directions: Write the 'LETTER' in the space next to the City, River, Gulf, or National Park.

Mexico – *G*	Rio Grande River – *F*	Dallas – *D*
Gulf of Mexico – *B*	Red River – *A*	Houston – *E*
Grand Canyon – *H*	Fort Worth – *C*	San Antonio – *I*

Copyright 2017. Blaine A. Helwig. All Rights Reserved

SOUTHWEST States – *Student Practice Resource*

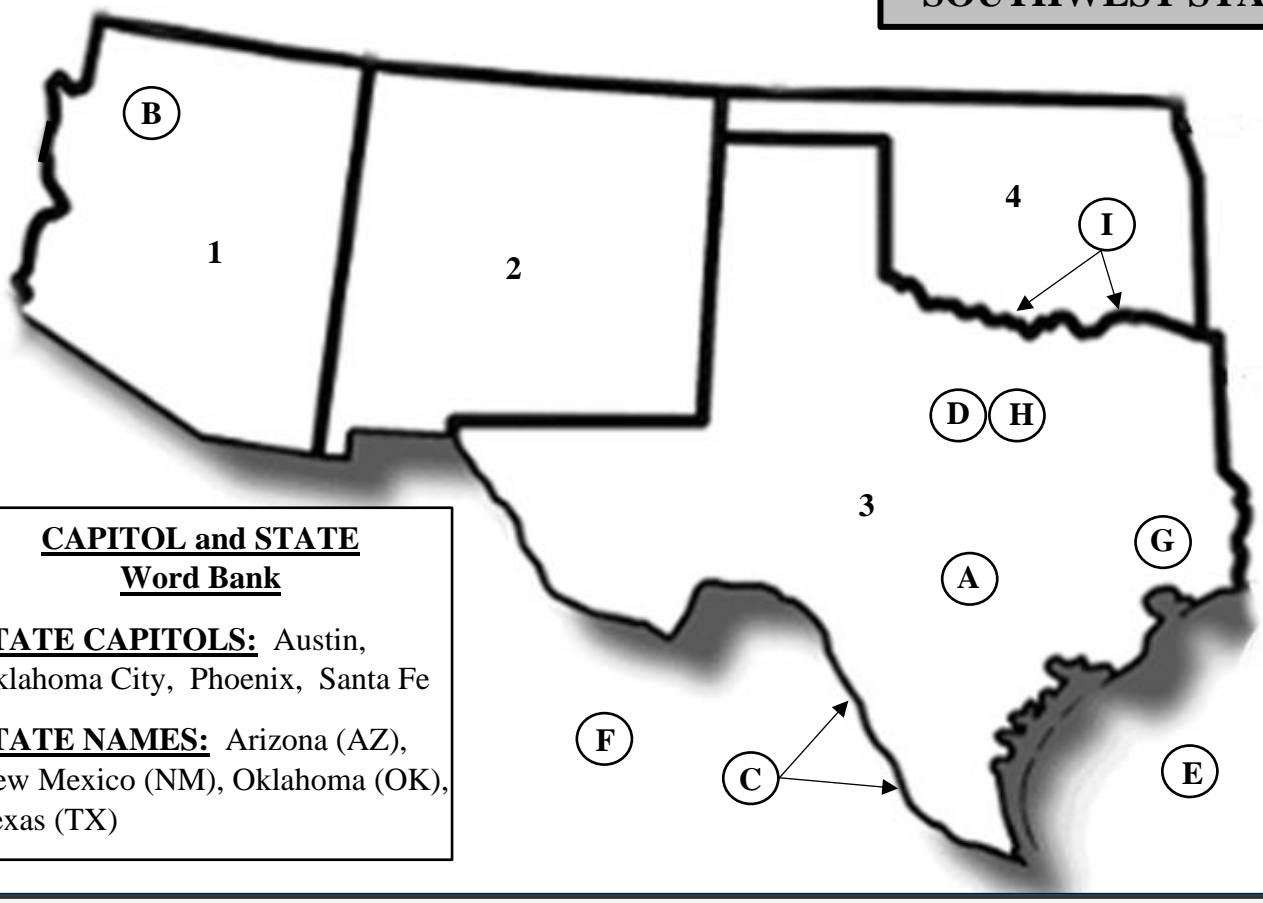

Name: _____

Directions: On the blanks provided, write the correct State and its Capitol that match the numbers on the States Diagram below. Use the Word Bank to assist you with correct spellings. Also, match the correct LETTER to its location in the section below labeled *'Other Points of Geographic Interest.'*

SOUTHWEST STATES

CAPITOL and STATE Word Bank

STATE CAPITOLS: Austin, Oklahoma City, Phoenix, Santa Fe

STATE NAMES: Arizona (AZ), New Mexico (NM), Oklahoma (OK), Texas (TX)

Capitol and State Answer Box – Abbreviate as needed for the State Names

1.) _____ **2.)** _____ **3.)** _____

4.) _____

Other Geographical Points of Interest

Directions: Write the 'LETTER' in the space next to the City, River, Gulf, or National Park.

Mexico – ____	**Rio Grande River – ____**	**Dallas – ____**
Gulf of Mexico – ____	**Red River – ____**	**Houston – ____**
Grand Canyon – ____	**Fort Worth – ____**	**San Antonio – ____**

Copyright 2017. Blaine A. Helwig. All Rights Reserved

SOUTHWEST States – *Student Practice Resource*

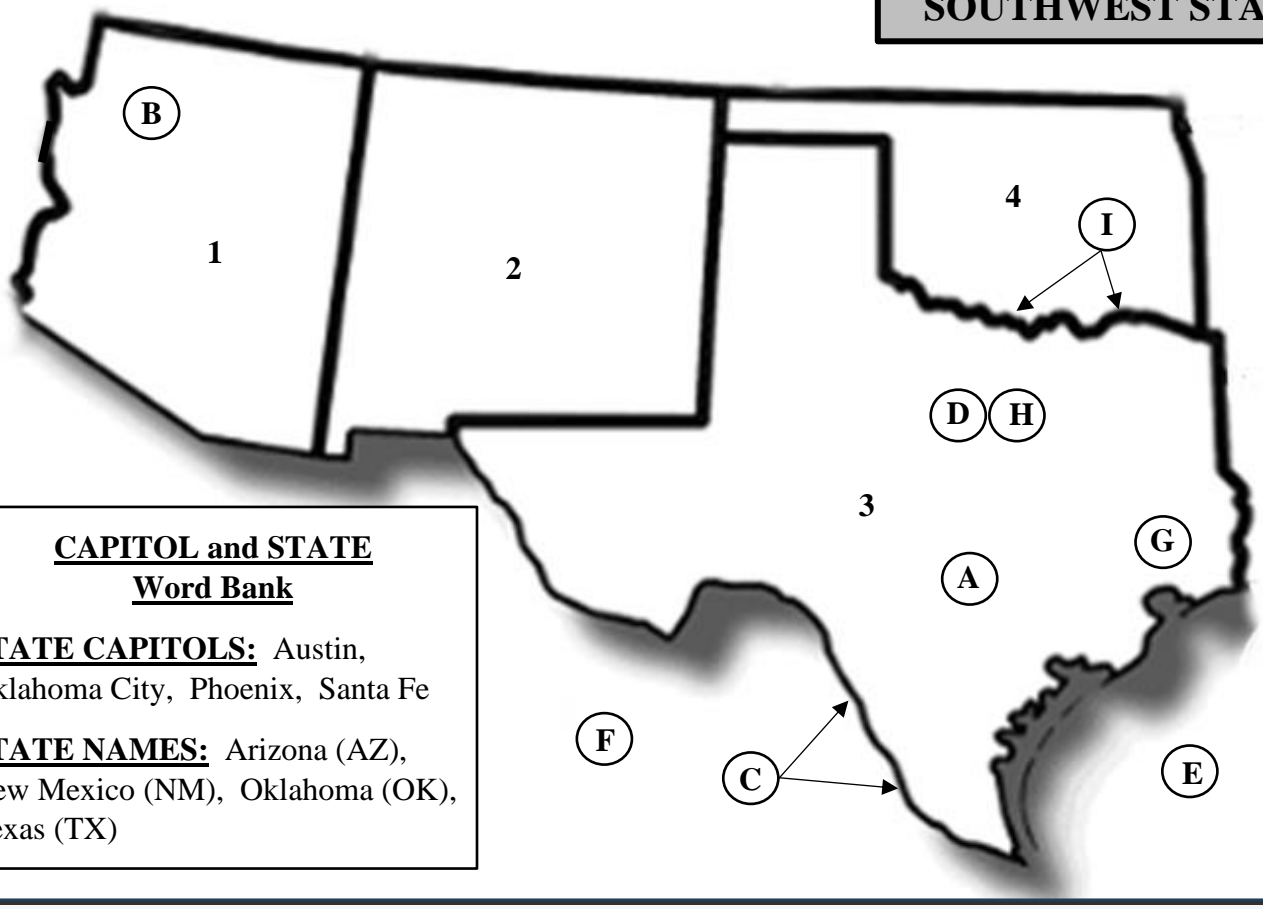

Answer Key

Name: _____

Directions: On the blanks provided, write the correct State and its Capitol that match the numbers on the States Diagram below. Use the Word Bank to assist you with correct spellings. Also, match the correct LETTER to its location in the section below labeled *'Other Points of Geographic Interest.'*

SOUTHWEST STATES

CAPITOL and STATE Word Bank

STATE CAPITOLS: Austin, Oklahoma City, Phoenix, Santa Fe

STATE NAMES: Arizona (AZ), New Mexico (NM), Oklahoma (OK), Texas (TX)

Capitol and State Answer Box – Abbreviate as needed for the State Names

1.) Phoenix, Arizona **2.) Santa Fe, New Mexico** **3.) Austin, Texas**

4.) Oklahoma City, Oklahoma

Other Geographical Points of Interest

Directions: Write the 'LETTER' in the space next to the City, River, Gulf, or National Park.

Mexico – *F*	**Rio Grande River – *C***	**Dallas – *H***
Gulf of Mexico – *E*	**Red River – *I***	**Houston – *G***
Grand Canyon – *B*	**Fort Worth – *D***	**San Antonio – *A***

Copyright 2017. Blaine A. Helwig. All Rights Reserved

SOUTHWEST States – Test

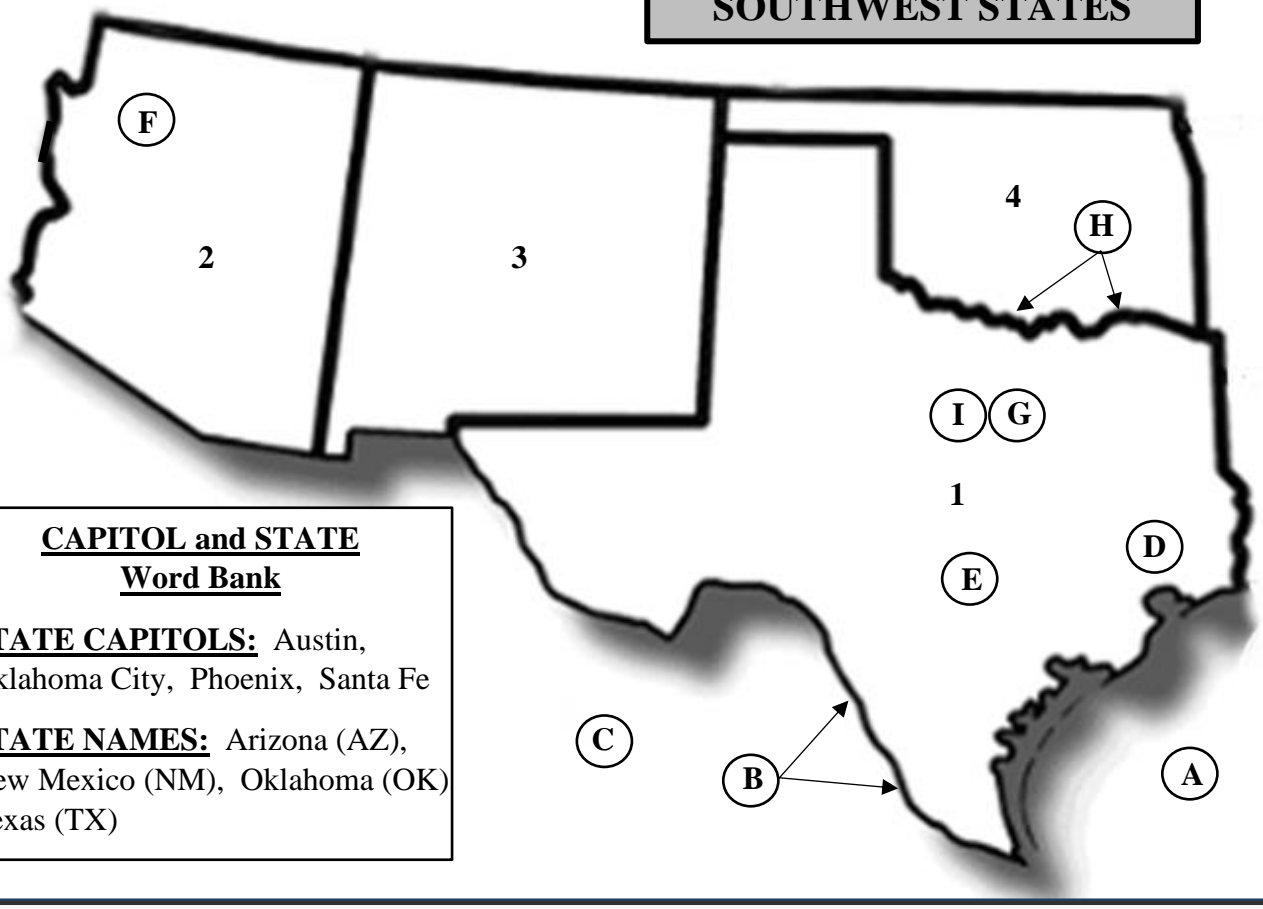

Name: _____

Directions: On the blanks provided, write the correct State and its Capitol that match the numbers on the States Diagram below. Use the Word Bank to assist you with correct spellings. Also, match the correct LETTER to its location in the section below labeled *'Other Points of Geographic Interest.'*

SOUTHWEST STATES

CAPITOL and STATE Word Bank

STATE CAPITOLS: Austin, Oklahoma City, Phoenix, Santa Fe

STATE NAMES: Arizona (AZ), New Mexico (NM), Oklahoma (OK) Texas (TX)

Capitol and State Answer Box – Abbreviate as needed for the State Names

1.) _____ **2.)** _____ **3.)** _____

4.) _____

Other Geographical Points of Interest

Directions: Write the 'LETTER' in the space next to the City, River, Gulf, or National Park.

Mexico – ____	**Rio Grande River – ____**	**Dallas – ____**
Gulf of Mexico – ____	**Red River – ____**	**Houston – ____**
Grand Canyon – ____	**Fort Worth – ____**	**San Antonio – ____**

Copyright 2017. Blaine A. Helwig. All Rights Reserved

SOUTHWEST States – Test

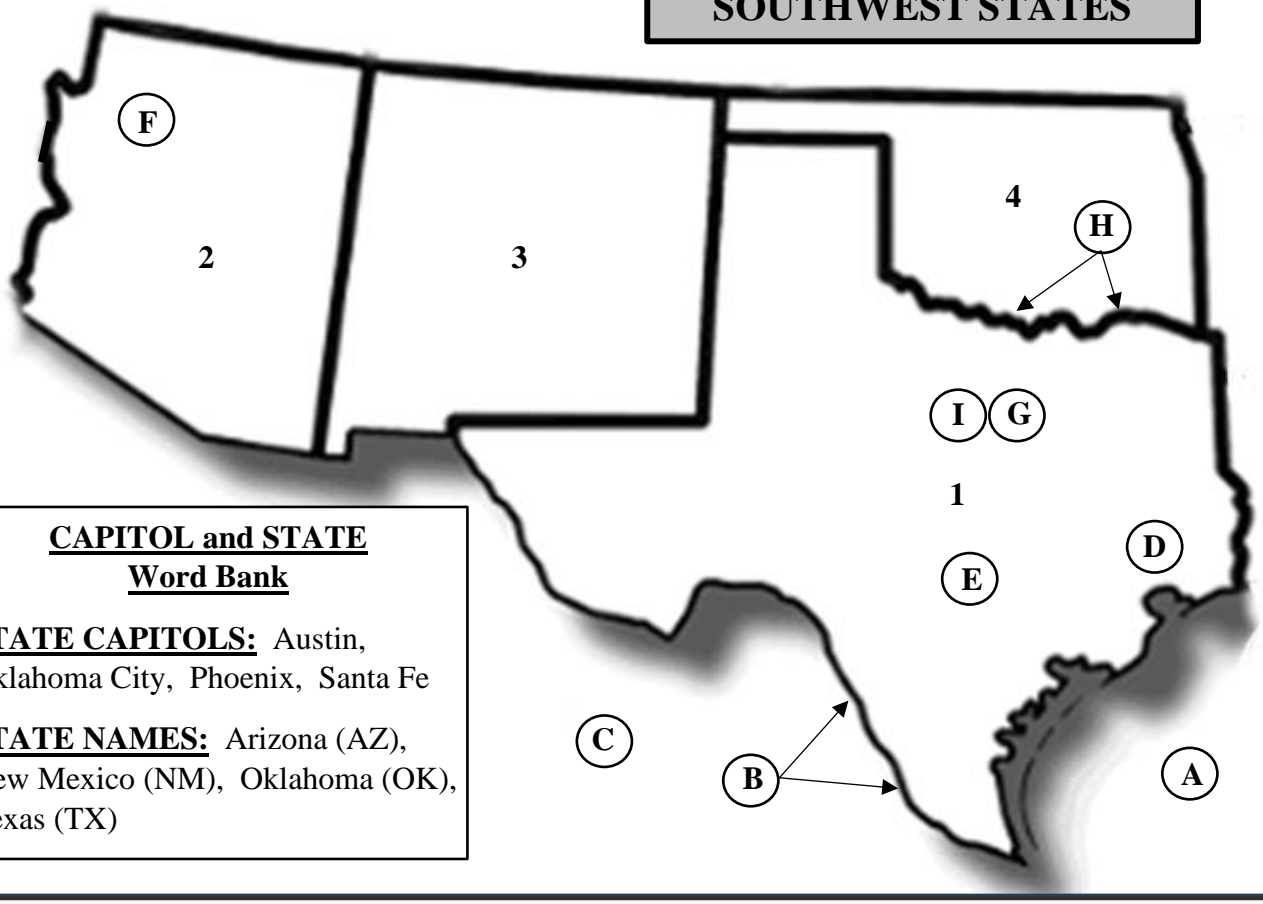

SOLUTION

Name: _____

Directions: On the blanks provided, write the correct State and its Capitol that match the numbers on the States Diagram below. Use the Word Bank to assist you with correct spellings. Also, match the correct LETTER to its location in the section below labeled *'Other Points of Geographic Interest.'*

SOUTHWEST STATES

CAPITOL and STATE Word Bank

STATE CAPITOLS: Austin, Oklahoma City, Phoenix, Santa Fe

STATE NAMES: Arizona (AZ), New Mexico (NM), Oklahoma (OK), Texas (TX)

Capitol and State Answer Box – Abbreviate as needed for the State Names

1.) Austin, Texas 2.) Phoenix, Arizona 3.) Santa Fe, New Mexico

4.) Oklahoma City, Oklahoma

Other Geographical Points of Interest

Directions: Write the 'LETTER' in the space next to the City, River, Gulf, or National Park.

Mexico – *C*	Rio Grande River – *B*	Dallas – *G*
Gulf of Mexico – *A*	Red River – *H*	Houston – *D*
Grand Canyon – *F*	Fort Worth – *I*	San Antonio – *E*

Copyright 2017. Blaine A. Helwig. All Rights Reserved

PACIFIC & MOUNTAIN States – *Teacher Class Practice*

PACIFIC and MOUNTAIN STATES

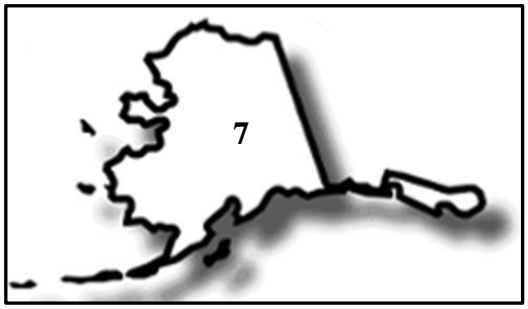

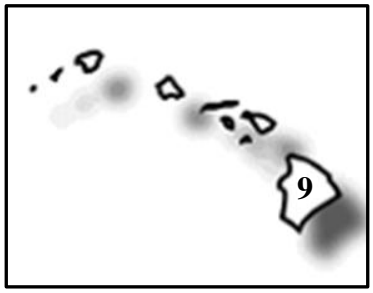

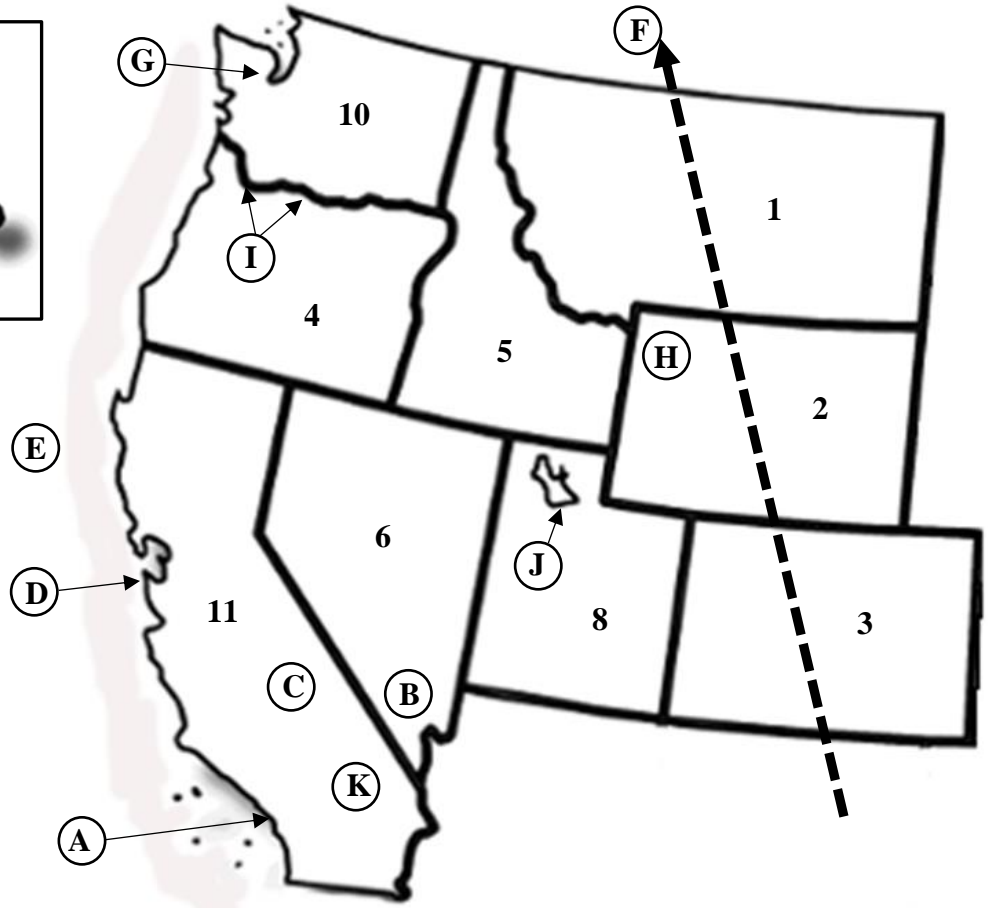

Mexico

CAPITOLS and STATES Word Bank	
CAPITOLS	**STATES**
Boise	Alaska
Carson City	California
Cheyenne	Colorado
Denver	Hawaii
Helena	Idaho
Honolulu	Montana
Juneau	Nevada
Olympia	Oregon
Sacramento	Utah
Salem	Washington
Salt Lake City	Wyoming

Other Geographical Points of Interest	
San Francisco	Los Angeles
Yellowstone	Columbia River
Death Valley	Seattle
Pacific Ocean	Rocky Mountains
Las Vegas	
Great Salt Lake	
Yosemite	

Copyright 2017. Blaine A. Helwig. All Rights Reserved

PACIFIC & MOUNTAIN States – *Teacher Class Practice*

SOLUTION | **PACIFIC and MOUNTAIN STATES** | **SOLUTION**

CAPITOL and STATE Word Bank

STATE CAPITOLS: Boise, Carson City, Cheyenne, Denver, Helena, Honolulu, Juneau, Olympia, Sacramento, Salem, Salt Lake City

STATE NAMES: Alaska (AK), California (CA), Colorado (CO), Hawaii (HI), Idaho (ID), Montana (MT) Nevada (NV), Oregon (OR), Utah (UT), Washington (WA), Wyoming (WY)

Capitol and State Answer Box – Abbreviate as needed for the State Names

1.) Helena, Montana	2.) Cheyenne, Wyoming	3.) Denver, Colorado
4.) Salem, Oregon	5.) Boise, Idaho	6.) Carson City, Nevada
7.) Juneau, Alaska	8.) Salt Lake City, Utah	9.) Honolulu, Hawaii
10.) Olympia, Washington	11.) Sacramento, California	

Other Geographical Points of Interest

Directions: Use the map on Page 1, write the 'LETTER' in the BOX next to the name of the city, lake, ocean, river, mountain range, lake or National Park.

1.)	Las Vegas	*B*	7.)	Great Salt Lake	*J*
2.)	Rocky Mountains	*F*	8.)	Pacific Ocean	*E*
3.)	Seattle	*G*	9.)	Death Valley	*K*
4.)	Los Angeles	*A*	10.)	Yellowstone	*H*
5.)	San Francisco	*D*	11.)	Columbia River	*I*
6.)	Yosemite	*C*			

Copyright 2017. Blaine A. Helwig. All Rights Reserved

Pacific and Mountain States – *Student Practice Resource*

Name: _____

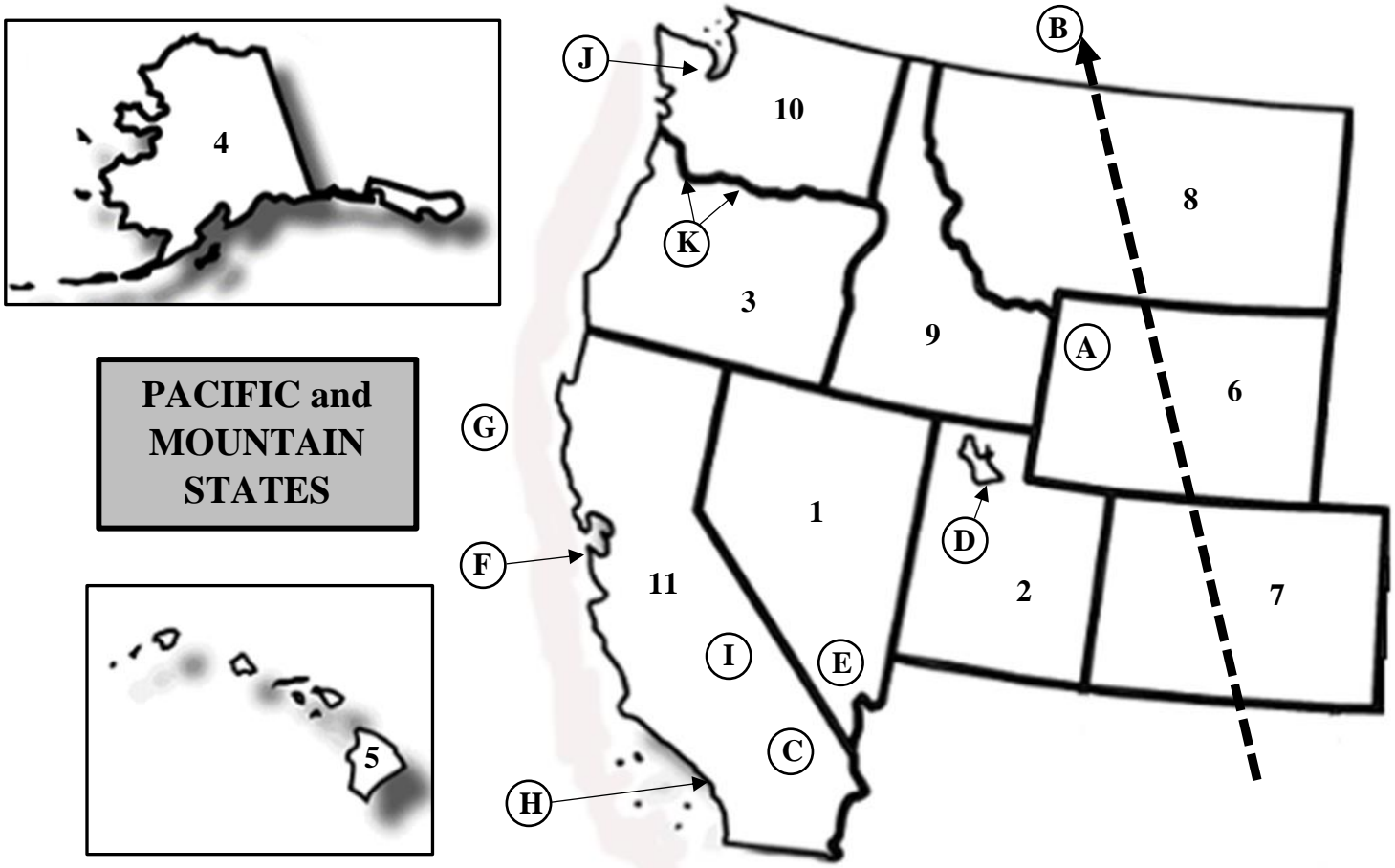

<u>Directions</u>: On the blanks provided, write the correct <u>State</u> and its <u>Capitol</u> that match the numbers on the States Diagram below. Use the Word Bank to assist you with correct spellings. Also, match the correct LETTER to its location in the section below labeled *'Other Points of Geographic Interest.'*

<u>CAPITOL and STATE Word Bank</u>

<u>STATE CAPITOLS:</u> Boise, Carson City, Cheyenne, Denver, Helena, Honolulu, Juneau, Olympia, Sacramento, Salem, Salt Lake City

<u>STATE NAMES:</u> Alaska (AK), California (CA), Colorado (CO), Hawaii (HI), Idaho (ID), Montana (MT) Nevada (NV), Oregon (OR), Utah (UT), Washington (WA), Wyoming (WY)

Capitol and State Answer Box – Abbreviate as needed for the State Names

1.) _____ **2.)** _____ **3.)** _____

4.) _____ **5.)** _____ **6.)** _____

7.) _____ **8.)** _____ **9.)** _____

10.) _____ **11.)** _____

Copyright 2017. Blaine A. Helwig. All Rights Reserved

PACIFIC & MOUNTAIN States – *Student Practice Resource*

Other Geographical Points of Interest

Directions: Use the map on Page 1, write the 'LETTER' in the BOX next to the name of the city, bay, lake, ocean, river, key, lake or monument.

1.) Las Vegas ☐
2.) Rocky Mountains ☐
3.) San Francisco ☐
4.) Yellowstone ☐
5.) Seattle ☐
6.) Great Salt Lake ☐
7.) Los Angeles ☐
8.) Yosemite ☐
9.) Columbia River ☐
10.) Pacific Ocean ☐
11.) Death Valley ☐

Capitol, State – Answer Box – Abbreviate the State Name, if Needed. Or, Write Directly on Map

1.) Carson City, Nevada
2.) Salt Lake City, Utah
3.) Salem, Oregon
4.) Juneau, Alaska
5.) Honolulu, Hawaii
6.) Cheyenne, Wyoming
7.) Denver, Colorado
8.) Helena, Montana
9.) Boise, Idaho
10.) Olympia, Washington
11.) Sacramento, California

ANSWER KEY: Other Geographical Points of Interest

1.) Las Vegas **E**
2.) Rocky Mountains **B**
3.) San Francisco **F**
4.) Yellowstone **A**
5.) Seattle **J**
6.) Great Salt Lake **D**
7.) Los Angeles **H**
8.) Yosemite **I**
9.) Columbia River **K**
10.) Pacific Ocean **G**
11.) Death Valley **C**

Copyright 2017. Blaine A. Helwig. All Rights Reserved

PACIFIC and MOUNTAIN States – Test

Name: _____

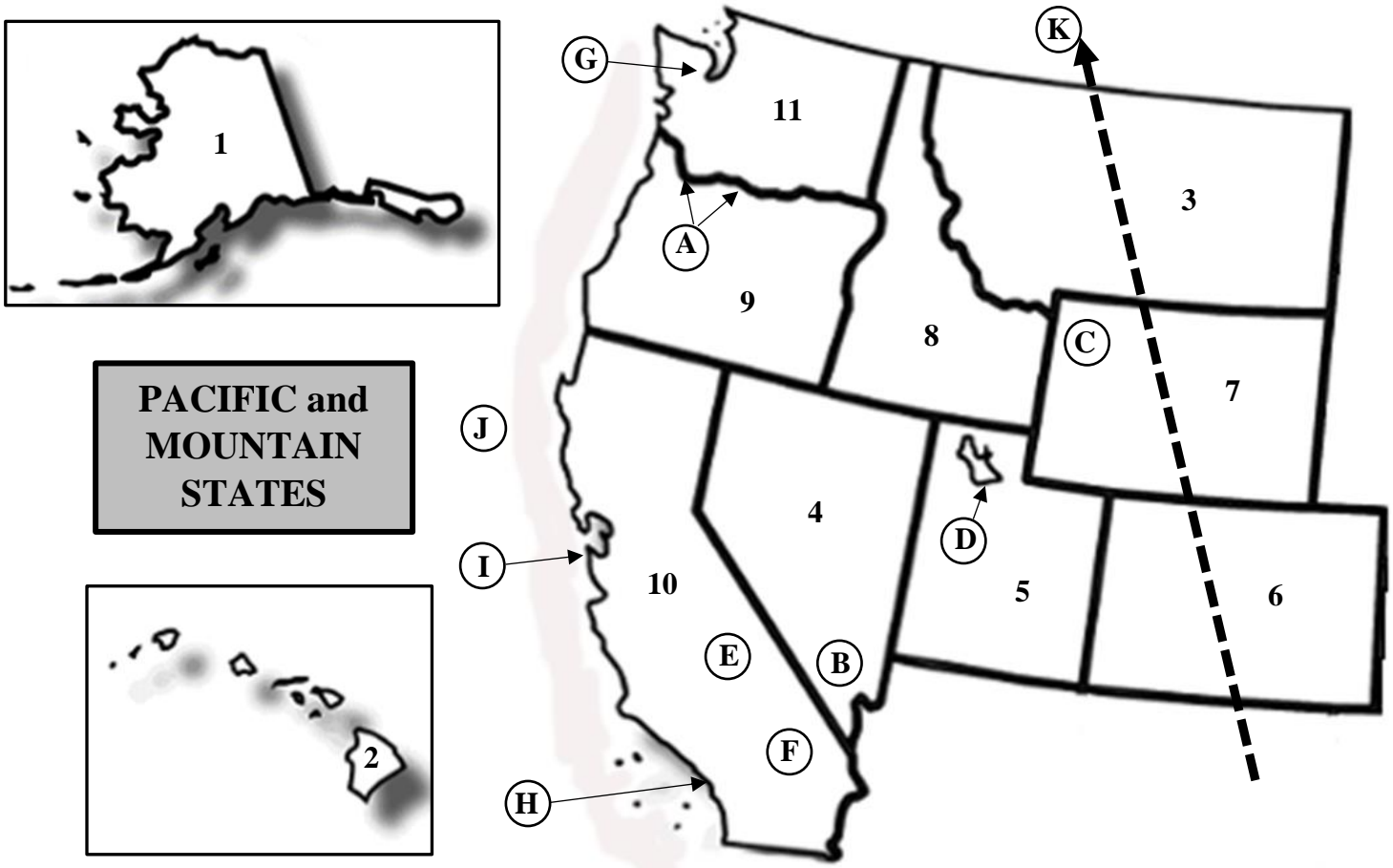

Directions: On the blanks provided, write the correct State and its Capitol that match the numbers on the States Diagram below. Use the Word Bank to assist you with correct spellings. Also, match the correct LETTER to its location in the section below labeled *'Other Points of Geographic Interest.'*

CAPITOL and STATE Word Bank

STATE CAPITOLS: Boise, Carson City, Cheyenne, Denver, Helena, Honolulu, Juneau, Olympia, Sacramento, Salem, Salt Lake City

STATE NAMES: Alaska (AK), California (CA), Colorado (CO), Hawaii (HI), Idaho (ID), Montana (MT) Nevada (NV), Oregon (OR), Utah (UT), Washington (WA), Wyoming (WY)

Capitol and State Answer Box – Abbreviate as needed for the State Names

1.) _____ **2.)** _____ **3.)** _____

4.) _____ **5.)** _____ **6.)** _____

7.) _____ **8.)** _____ **9.)** _____

10.) _____ **11.)** _____

Copyright 2017. Blaine A. Helwig. All Rights Reserved

Pacific and Mountain States – Test

Name: _____

Directions: Place the correct LETTER after the name of the geographical interest shown on Page 1 on the map of the Great Plains. Use the Word Bank, below, to assist you in the correct spellings of the names of the capitols and states on Page 1 of 2.

PACIFIC and MOUNTAIN STATES

CAPITOLS and STATES Word Bank			
CAPITOLS		**STATES**	
Boise	Juneau	Alaska	Nevada
Carson City	Olympia	California	Oregon
Cheyenne	Sacramento	Colorado	Utah
Denver	Salem	Hawaii	Washington
Helena	Salt Lake City	Idaho	Wyoming
Honolulu		Montana	

Other Geographical Points of Interest

Directions: Use the map on Page 1 of 2, write the 'LETTER' in the BOX next to the name of the city, lake, ocean, river, mountain or national park.

1.) Great Salt Lake ☐

2.) Mount Denali ☐

3.) San Francisco ☐

4.) Los Angeles ☐

5.) Seattle ☐

6.) Yellowstone ☐

7.) Pacific Ocean ☐

8.) Columbia River ☐

9.) Death Valley ☐

10.) Yosemite ☐

11.) Rocky Mountains ☐

12.) Las Vegas ☐

Copyright 2017. Blaine A. Helwig. All Rights Reserved

PACIFIC and MOUNTAIN States – Test

SOLUTION

Name: _____

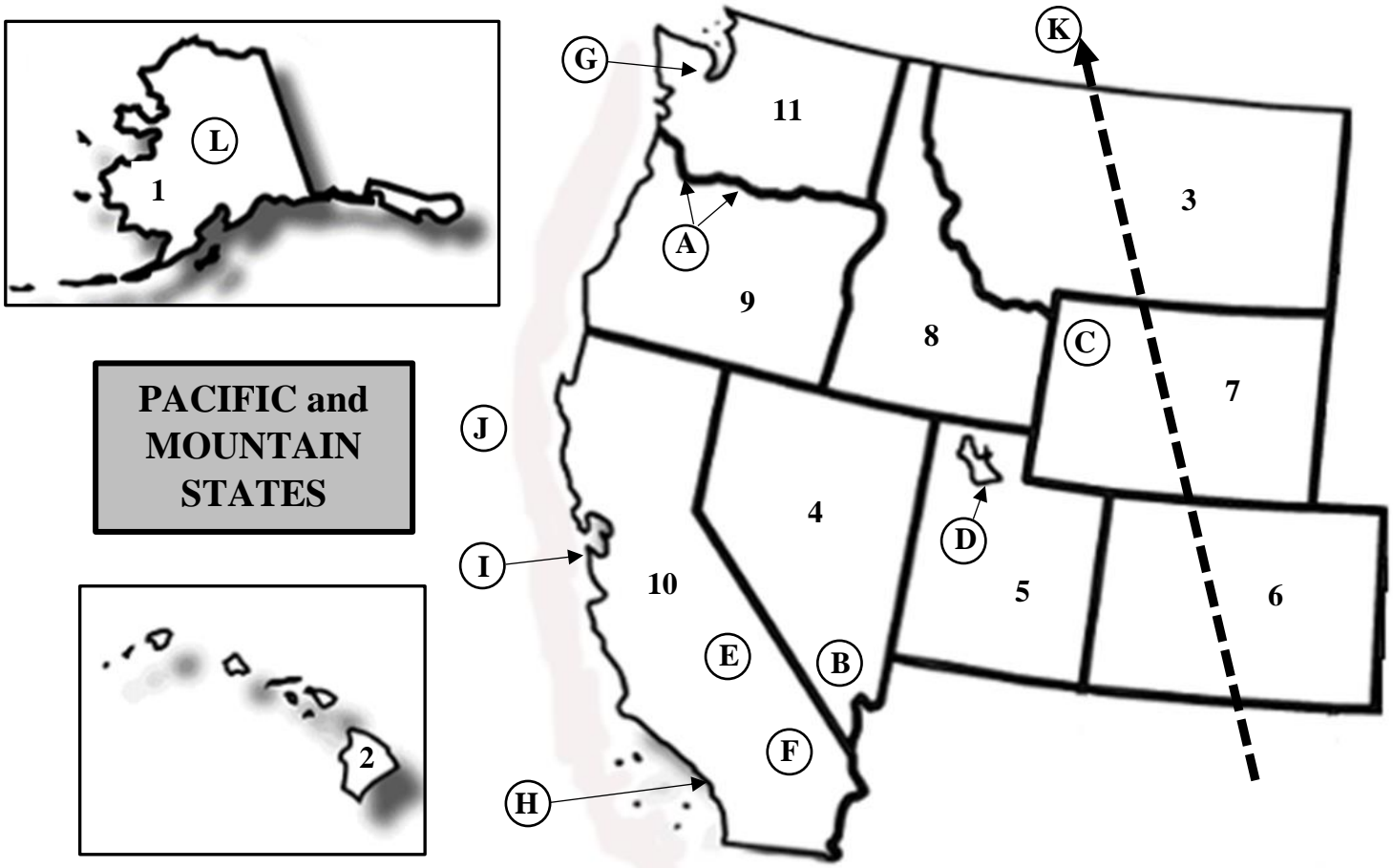

Directions: On the blanks provided, write the correct State and its Capitol that match the numbers on the States Diagram below. Use the Word Bank to assist you with correct spellings. Also, match the correct LETTER to its location in the section below labeled *'Other Points of Geographic Interest.'*

CAPITOL and STATE Word Bank

STATE CAPITOLS: Boise, Carson City, Cheyenne, Denver, Helena, Honolulu, Juneau, Olympia, Sacramento, Salem, Salt Lake City

STATE NAMES: Alaska (AK), California (CA), Colorado (CO), Hawaii (HI), Idaho (ID), Montana (MT) Nevada (NV), Oregon (OR), Utah (UT), Washington (WA), Wyoming (WY)

Capitol and State Answer Box – Abbreviate as needed for the State Names

1.) Juneau, Alaska
2.) Honolulu, Hawaii
3.) Helena, Montana
4.) Carson City, Nevada
5.) Salt Lake City, Utan
6.) Denver, Colorado
7.) Cheyenne, Wyoming
8.) Boise, Idaho
9.) Salem, Oregon
10.) Sacramento, California
11.) Olympia, Washington

Copyright 2017. Blaine A. Helwig. All Rights Reserved

Pacific and Mountain States – Test

SOLUTION

Name: _____

Directions: Place the correct LETTER after the name of the geographical interest shown on Page 1 on the map of the Great Plains. Use the Word Bank, below, to assist you in the correct spellings of the names of the capitols and states on Page 1 of 2.

PACIFIC and MOUNTAIN STATES

CAPITOLS and STATES Word Bank			
CAPITOLS		**STATES**	
Boise	Juneau	Alaska	Nevada
Carson City	Olympia	California	Oregon
Cheyenne	Sacramento	Colorado	Utah
Denver	Salem	Hawaii	Washington
Helena	Salt Lake City	Idaho	Wyoming
Honolulu		Montana	

Other Geographical Points of Interest

Directions: Use the map on Page 1 of 2, write the 'LETTER' in the BOX next to the name of the city, lake, ocean, river, mountain or national park.

1.) Great Salt Lake **D**

2.) Mount Denali **L**

3.) San Francisco **I**

4.) Los Angeles **H**

5.) Seattle **G**

6.) Yellowstone **C**

7.) Pacific Ocean **J**

8.) Columbia River **A**

9.) Death Valley **F**

10.) Yosemite **E**

11.) Rocky Mountains **K**

12.) Las Vegas **B**

Copyright 2017. Blaine A. Helwig. All Rights Reserved

UNITED STATES – CAPITOLS AND STATES FINAL TEST

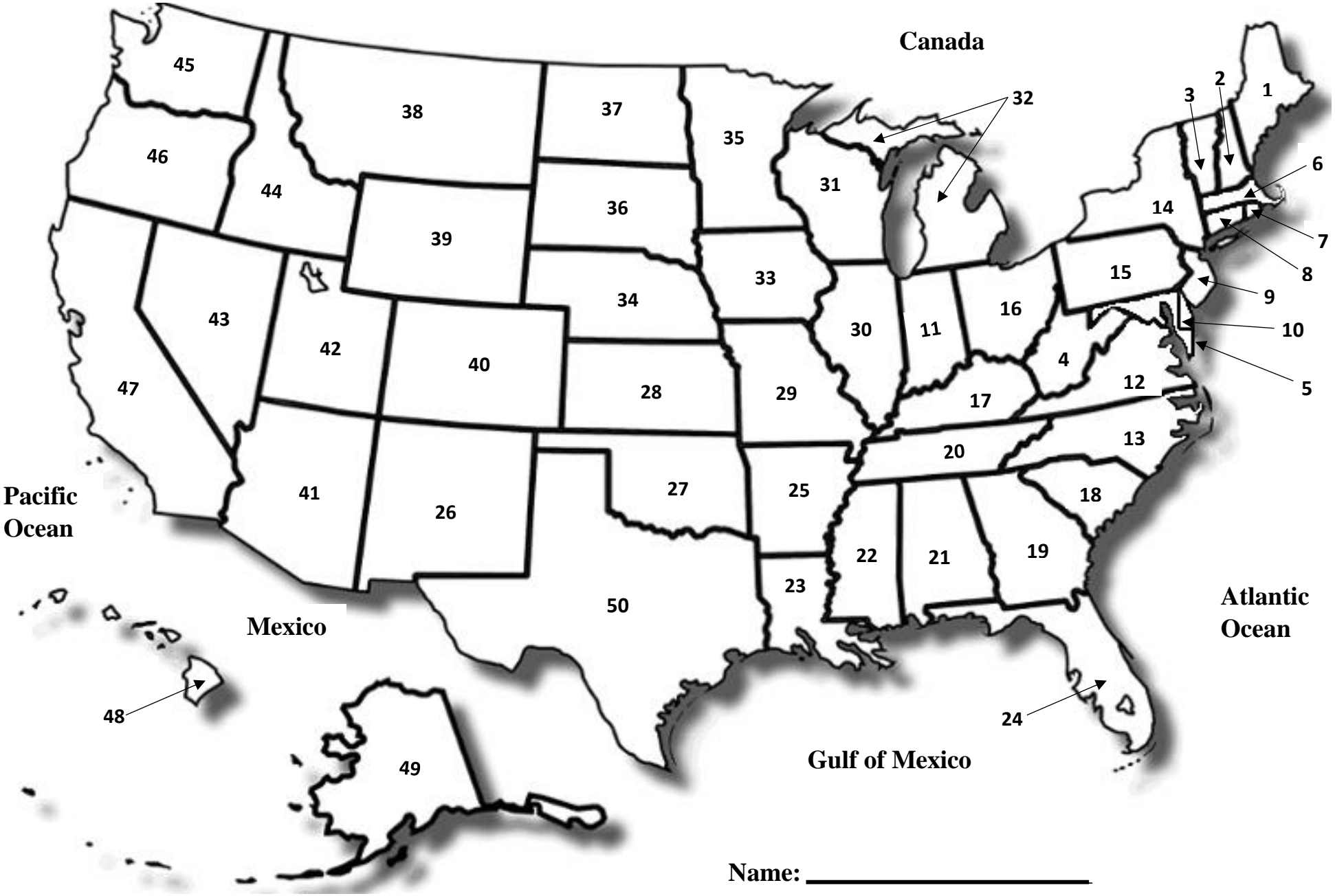

Directions: On the blanks provided, write the correct State and its Capitol that match the numbers on the States Diagram below. Use the Word Bank (Page 5 of 5) to assist you with correct spellings.

Name: _____

Copyright 2017. Blaine A. Helwig. All Rights Reserved

UNITED STATES – CAPITOLS AND STATES FINAL TEST

Name: _____

Directions: Use the Blanks provided below to write the capitol and state name for each number on the States Map on Page 1 of 5. Use the WORD BANK on page 5 of 5 to assist with the spellings.

Capitol	State
1.)	1.)
2.)	2.)
3.)	3.)
4.)	4.)
5.)	5.)
6.)	6.)
7.)	7.)
8.)	8.)
9.)	9.)
10.)	10.)
11.)	11.)
12.)	12.)
13.)	13.)
14.)	14.)
15.)	15.)
16.)	16.)
17.)	17.)
18.)	18.)
19.)	19.)
20.)	20.)

Copyright 2017. Blaine A. Helwig. All Rights Reserved

UNITED STATES – CAPITOLS AND STATES FINAL TEST

Name: _____

Directions: Use the Blanks provided below to write the capitol and state name for each number on the States Map on Page 1 of 5. Use the WORD BANK on page 5 of 5 to assist with the spellings.

Capitol	State
21.)	21.)
22.)	22.)
23.)	23.)
24.)	24.)
25.)	25.)
26.)	26.)
27.)	27.)
28.)	28.)
29.)	29.)
30.)	30.)
31.)	31.)
32.)	32.)
33.)	33.)
34.)	34.)
35.)	35.)
36.)	36.)
37.)	37.)
38.)	38.)
39.)	39.)
40.)	40.)

Copyright 2017. Blaine A. Helwig. All Rights Reserved

UNITED STATES – CAPITOLS AND STATES FINAL TEST

Name: _____

Directions: Use the Blanks provided below to write the capitol and state name for each number on the States Map on Page 1 of 5. Use the WORD BANK on page 5 of 5 to assist with the spellings.

Capitol	State
41.)	41.)
42.)	42.)
43.)	43.)
44.)	44.)
45.)	45.)
46.)	46.)
47.)	47.)
48.)	48.)
49.)	49.)
50.)	50.)

Copyright 2017. Blaine A. Helwig. All Rights Reserved

UNITED STATES – CAPITOLS AND STATES FINAL TEST

Name: _____

Directions: Use the WORD BANK on page 5 of 5 to assist with the spellings of capitols and state names.

Capitol Names (Alphabetical Order)	
Albany	Jackson
Annapolis	Jefferson City
Atlanta	Lansing
Augusta	Lincoln
Austin	Little Rock
Baton Rouge	Madison
Bismarck	Montgomery
Boise	Montpelier
Boston	Nashville
Carson City	Olympia
Charleston	Oklahoma City
Cheyenne	Phoenix
Columbia	Pierre
Columbus	Providence
Concord	Raleigh
Denver	Richmond
Dover	Sacramento
Des Moines	Salem
Frankfort	Salt Lake City
Harrisburg	Santa Fe
Hartford	Springfield
Helena	St. Paul
Honolulu	Tallahassee
Indianapolis	Topeka
Jackson	Trenton

State Names (Alphabetical Order)	
Alabama	Montana
Alaska	Nebraska
Arizona	Nevada
Arkansas	New Hampshire
California	New Jersey
Colorado	New Mexico
Connecticut	New York
Delaware	North Carolina
Florida	North Dakota
Georgia	Ohio
Hawaii	Oklahoma
Idaho	Oregon
Illinois	Pennsylvania
Indiana	Rhode Island
Iowa	South Carolina
Kansas	South Dakota
Kentucky	Tennessee
Louisiana	Texas
Maine	Utah
Maryland	Vermont
Massachusetts	Virginia
Michigan	Washington
Minnesota	West Virginia
Mississippi	Wisconsin
Missouri	Wyoming

Copyright 2017. Blaine A. Helwig. All Rights Reserved

UNITED STATES – CAPITOLS AND STATES FINAL TEST

SOLUTION

Name: _____

Directions: Use the Blanks provided below to write the capitol and state name for each number on the States Map on Page 1 of 5. Use the WORD BANK on page 5 of 5 to assist with the spellings.

Capitol	State
1.) Augusta	1.) Maine
2.) Concord	2.) New Hampshire
3.) Montpelier	3.) Vermont
4.) Charleston	4.) West Virginia
5.) Annapolis	5.) Maryland
6.) Boston	6.) Massachusetts
7.) Providence	7.) Rhode Island
8.) Hartford	8.) Connecticut
9.) Trenton	9.) New Jersey
10.) Dover	10.) Delaware
11.) Indianapolis	11.) Indiana
12.) Richmond	12.) Virginia
13.) Raleigh	13.) North Carolina
14.) Albany	14.) New York
15.) Harrisburg	15.) Pennsylvania
16.) Columbus	16.) Ohio
17.) Frankfort	17.) Kentucky
18.) Columbia	18.) South Carolina
19.) Atlanta	19.) Georgia
20.) Nashville	20.) Tennessee

Copyright 2017. Blaine A. Helwig. All Rights Reserved

UNITED STATES – CAPITOLS AND STATES FINAL TEST

SOLUTION

Name: _____

Directions: Use the Blanks provided below to write the capitol and state name for each number on the States Map on Page 1 of 5. Use the WORD BANK on page 5 of 5 to assist with the spellings.

Capitol	State
21.) **Montgomery**	21.) **Alabama**
22.) **Jackson**	22.) **Mississippi**
23.) **Baton Rouge**	23.) **Louisiana**
24.) **Tallahassee**	24.) **Florida**
25.) **Little Rock**	25.) **Arkansas**
26.) **Santa Fe**	26.) **New Mexico**
27.) **Oklahoma City**	27.) **Oklahoma**
28.) **Topeka**	28.) **Kansas**
29.) **Jefferson City**	29.) **Missouri**
30.) **Springfield**	30.) **Illinois**
31.) **Madison**	31.) **Wisconsin**
32.) **Lansing**	32.) **Michigan**
33.) **Des Moines**	33.) **Iowa**
34.) **Lincoln**	34.) **Nebraska**
35.) **St. Paul**	35.) **Minnesota**
36.) **Pierre**	36.) **South Dakota**
37.) **Bismarck**	37.) **North Dakota**
38.) **Helena**	38.) **Montana**
39.) **Cheyenne**	39.) **Wyoming**
40.) **Denver**	40.) **Colorado**

Copyright 2017. Blaine A. Helwig. All Rights Reserved

UNITED STATES – CAPITOLS AND STATES FINAL TEST

SOLUTION

Name: _____

Directions: Use the Blanks provided below to write the capitol and state name for each number on the States Map on Page 1 of 5. Use the WORD BANK on page 5 of 5 to assist with the spellings.

Capitol	State
41.) **Phoenix**	41.) **Arizona**
42.) **Salt Lake City**	42.) **Utah**
43.) **Carson City**	43.) **Nevada**
44.) **Boise**	44.) **Idaho**
45.) **Olympia**	45.) **Washington**
46.) **Salem**	46.) **Oregon**
47.) **Sacramento**	47.) **California**
48.) **Honolulu**	48.) **Hawaii**
49.) **Juneau**	49.) **Alaska**
50.) **Austin**	50.) **Texas**

Copyright 2017. Blaine A. Helwig. All Rights Reserved

UNITED STATES of AMERICA

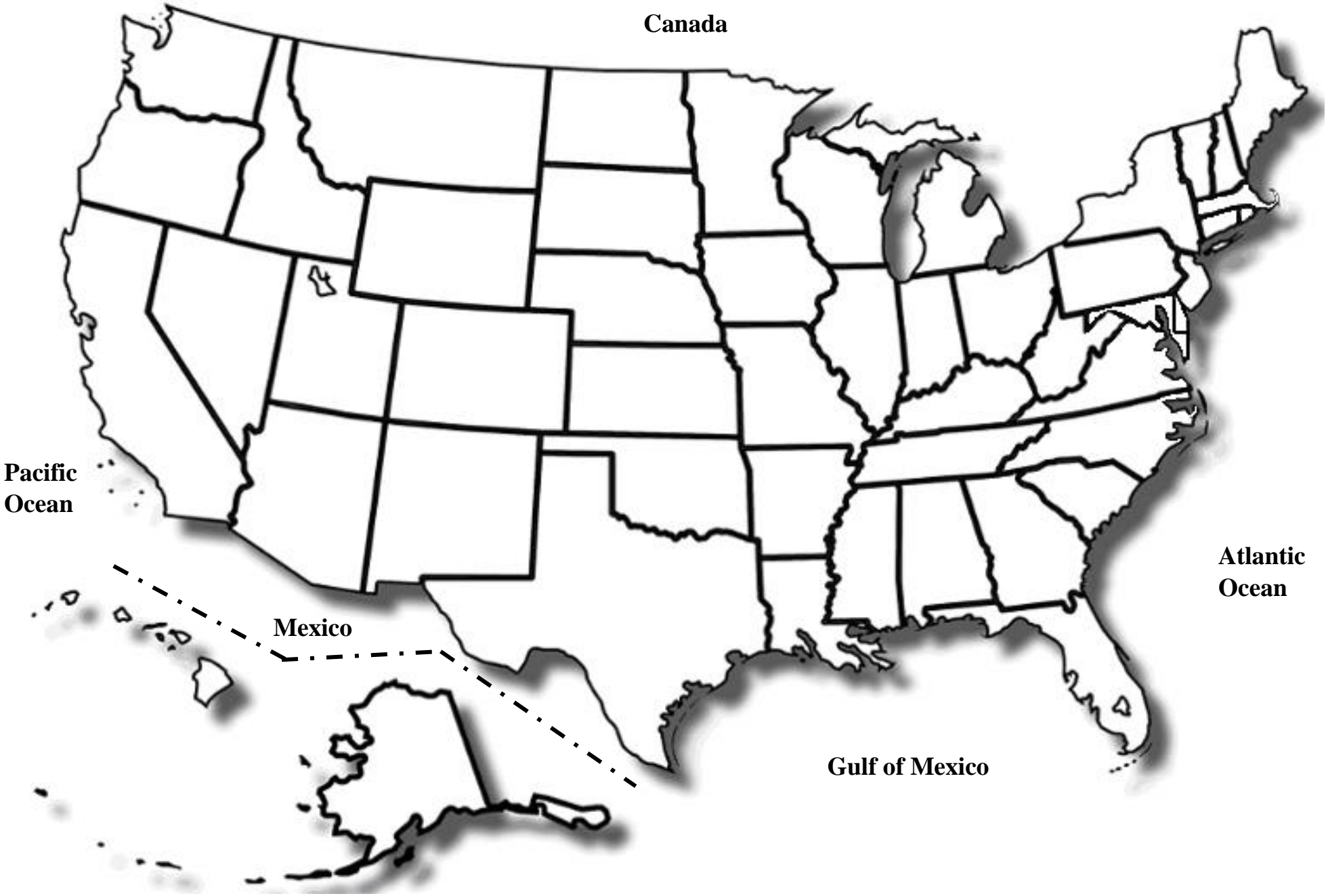

Name: _____

Copyright 2017. Blaine A. Helwig. All Rights Reserved